Which Bar Graph Is Correct?

Name:

#1

Christopher likes toy vehicles and made a chart of the ones he owns. There is 1 plane and 1 sports car. Which bar graph corresponds to the toys Christopher has?

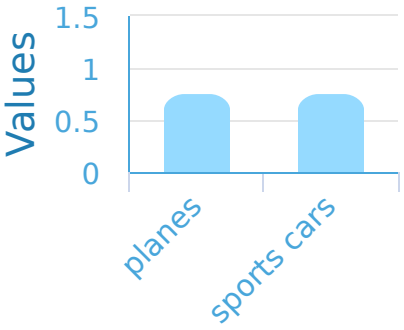

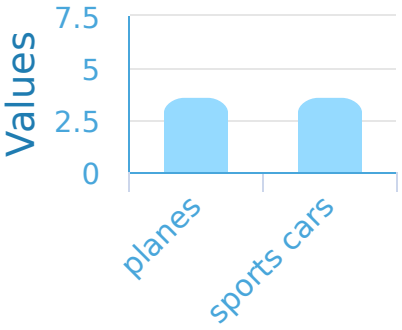

Show your work

#2

Ethan likes toy vehicles and made a chart of the ones he owns. There are 3 sports cars and 5 trains. Which bar graph corresponds to the toys Ethan has?

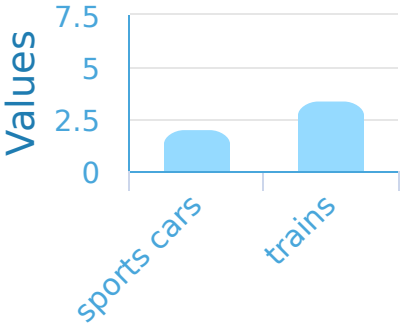

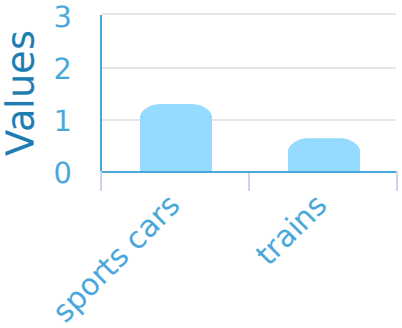

Show your work

#3

Evan likes toy vehicles and made a chart of the ones he owns. There are 5 sports cars and 4 planes. Which bar graph corresponds to the toys Evan has?

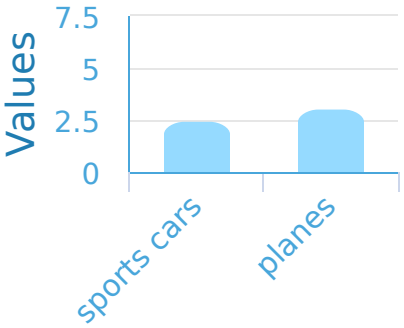

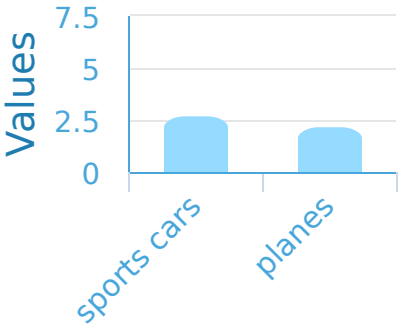

Show your work

TeachMe, Inc. ©2025 All rights reserved.

#4

Ryan loves making graphs. At the sphere store he saw 4 grapes and 1 globe. Which bar graph corresponds to what Ryan saw?

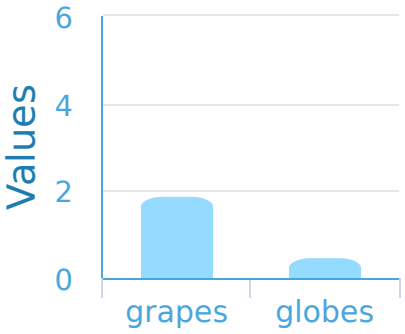

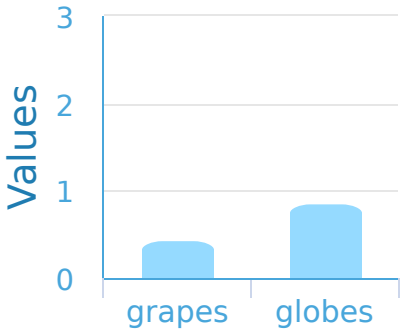

Show your work

#5

Alexa's mom gave her a chart of the fruits she needs to buy. The chart has 4 bananas and 3 apples. Which bar graph corresponds to what Alexa needs to buy?

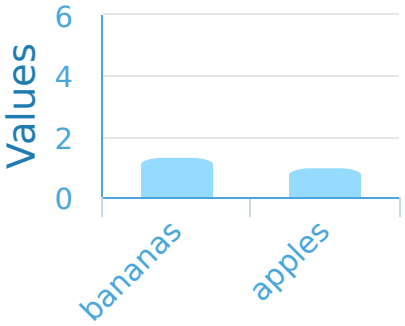

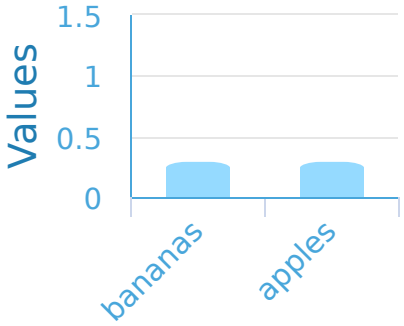

Show your work

#6

In the school gym Hailey saw 4 soccer balls and 4 baseballs. Which bar graph corresponds to what Hailey saw?

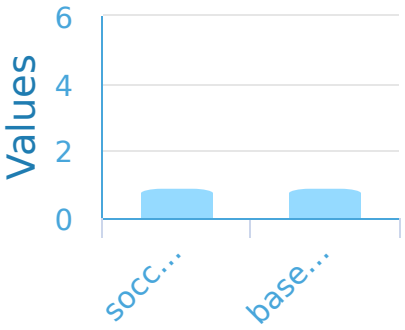

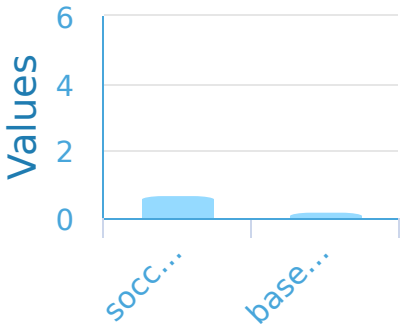

Show your work

TeachMe, Inc. ©2025 All rights reserved.

#7

In Mackenzie's kitchen there are 3 plates and 5 teacups. Which bar graph corresponds to the contents of the kitchen?

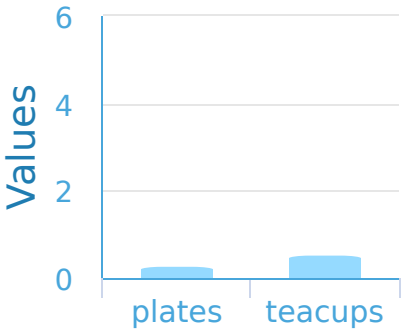

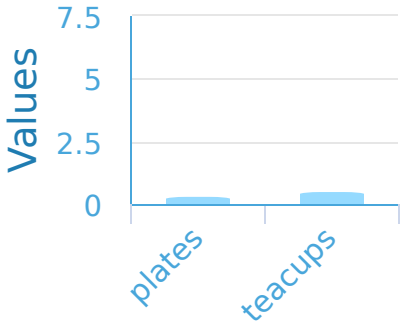

Show your work

#8

For a pirate school assignment Andrew made a chart of the furniture in his room. There are 2 chairs and 4 lamps. Which bar graph corresponds to Andrew's furniture?

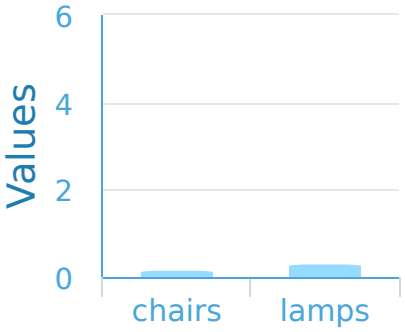

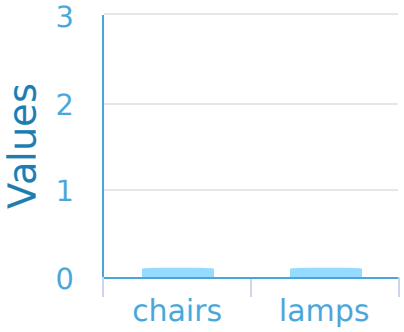

Show your work

#9

Angela likes toy vehicles and made a chart of the ones she owns. There are 5 sports cars and 1 fire truck. Which bar graph corresponds to the toys Angela has?

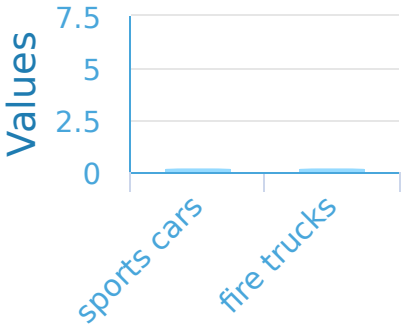

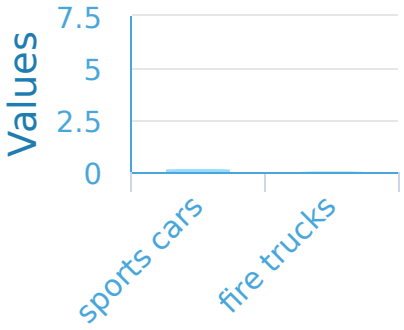

Show your work

TeachMe, Inc. ©2025 All rights reserved.

#10

Darren's mom gave him a chart of the fruits he needs to buy. The chart has 4 grapes and 4 apples. Which bar graph corresponds to what Darren needs to buy?

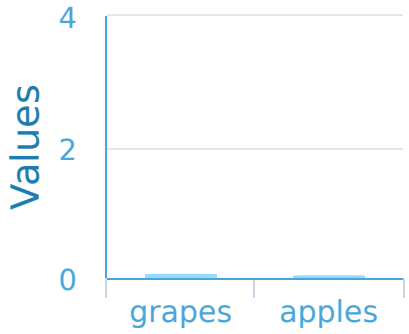

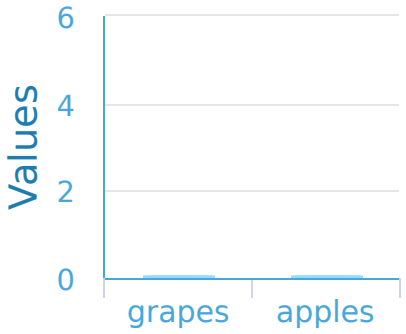

Show your work

#11

For a pirate school assignment Evan made a chart of the furniture in his room. There is 1 chair and 1 trash can. Which bar graph corresponds to Evan's furniture?

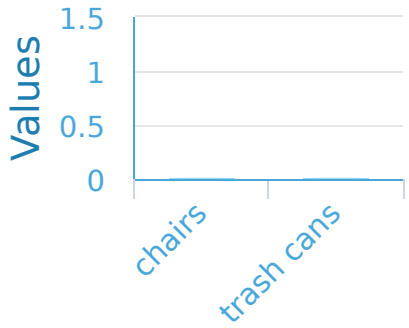

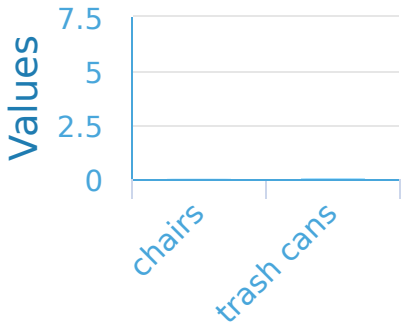

Show your work

#12

In his pocket William has 3 dimes and 4 nickels. Which bar graph corresponds to the money in William's pocket?

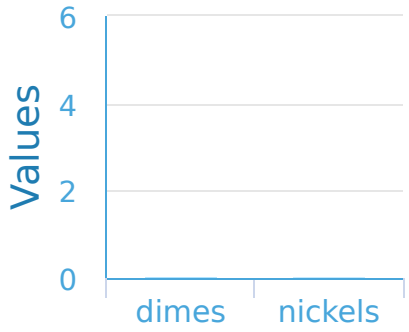

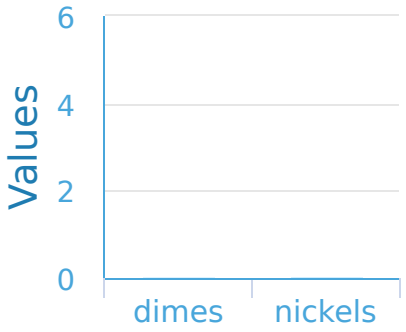

Show your work

TeachMe, Inc. ©2025 All rights reserved.

Question	Answer
#1	choice 1
#2	choice 1
#3	choice 2
#4	choice 1
#5	choice 1
#6	choice 1
#7	choice 2
#8	choice 1
#9	choice 2
#10	choice 2
#11	choice 1
#12	choice 2

TeachMe, Inc. ©2025 All rights reserved.