#1

Which diagram represents this object?

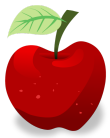

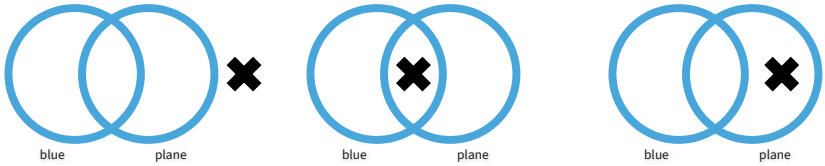

Show your work

#2

Which diagram represents this object?

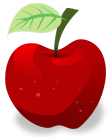

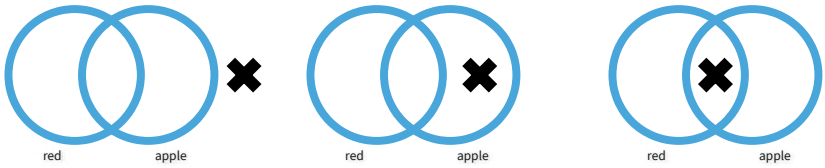

Show your work

#3

Which diagram represents this object?

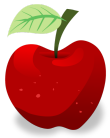

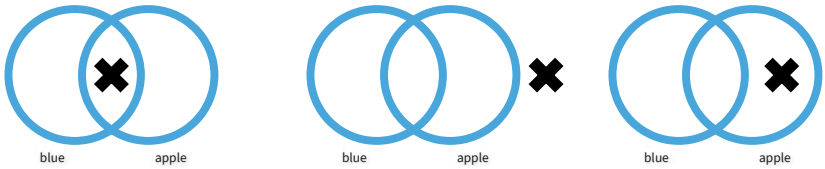

Show your work

TeachMe, Inc. ©2025 All rights reserved.

#4

Which diagram represents this object?

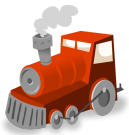

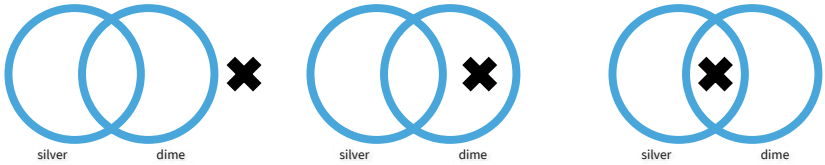

Show your work

#5

Which diagram represents this object?

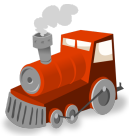

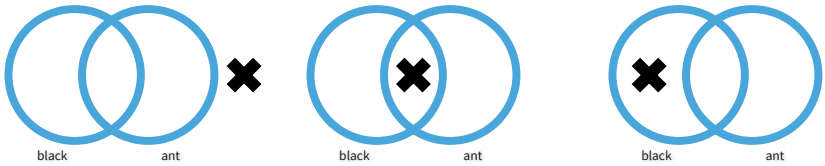

Show your work

#6

Which diagram represents this object?

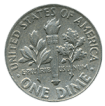

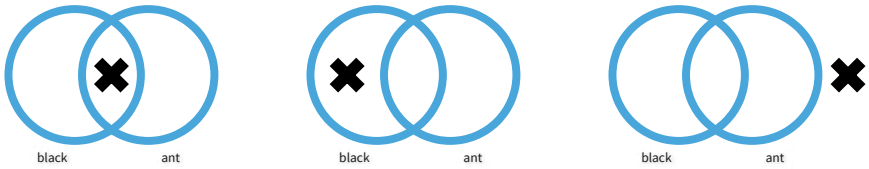

Show your work

TeachMe, Inc. ©2025 All rights reserved.

#7

Which diagram represents this object?

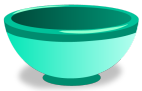

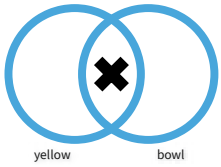

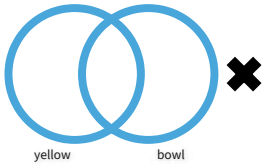

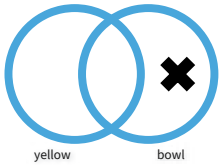

Show your work

#8

Which diagram represents this object?

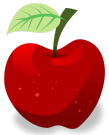

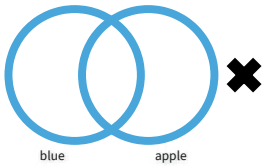

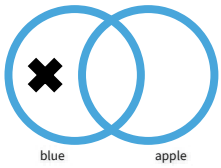

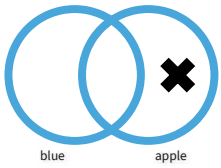

Show your work

#9

Which diagram represents this object?

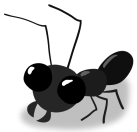

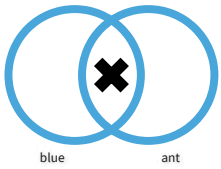

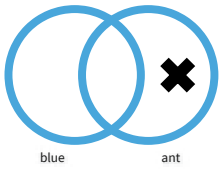

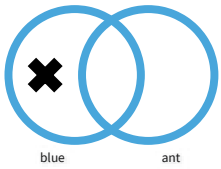

Show your work

TeachMe, Inc. ©2025 All rights reserved.

#10

Which diagram represents this object?

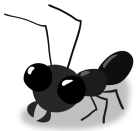

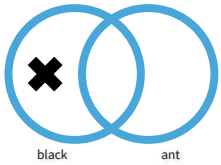

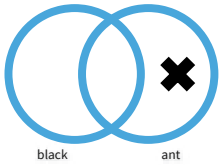

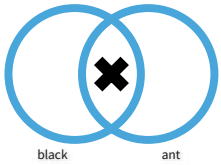

Show your work

#11

Which diagram represents this object?

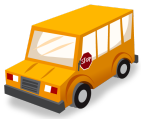

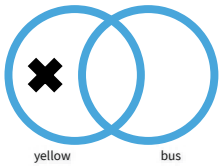

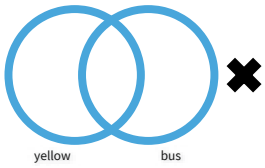

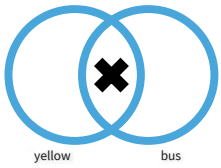

Show your work

#12

Which diagram represents this object?

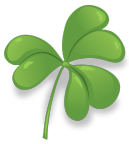

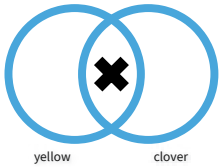

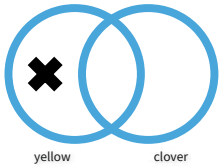

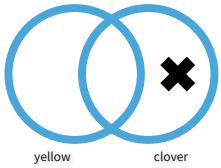

Show your work

TeachMe, Inc. ©2025 All rights reserved.

Question	Answer
#1	choice 1
#2	choice 3
#3	choice 3
#4	choice 1
#5	choice 1
#6	choice 3
#7	choice 3
#8	choice 3
#9	choice 2
#10	choice 3
#11	choice 3
#12	choice 3

TeachMe, Inc. ©2025 All rights reserved.