Which Bar Graph Is Correct?

Name:

#1

In his pocket Zachary has 8 pennies and 4 dimes. Which bar graph corresponds to the money in Zachary's pocket?

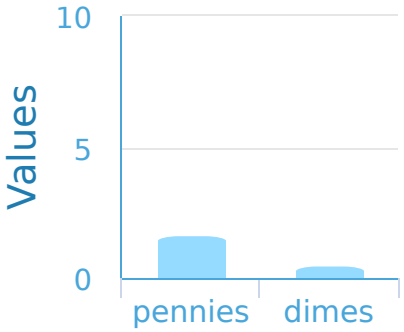

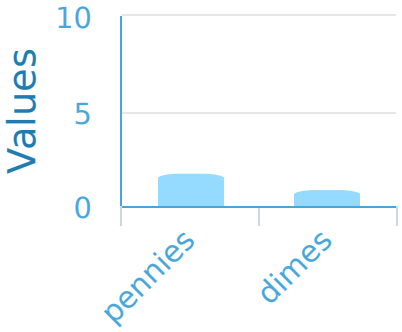

Show your work

#2

Brayden loves making graphs. At the sphere store he saw 9 grapes and 5 soccer balls. Which bar graph corresponds to what Brayden saw?

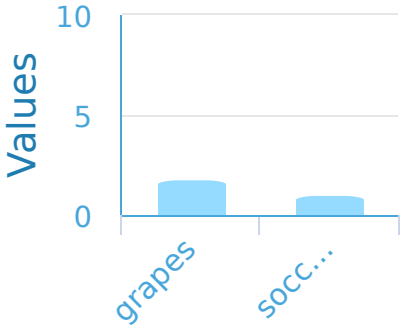

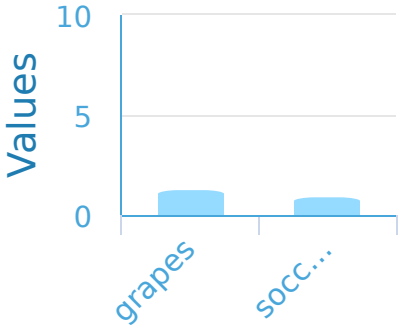

Show your work

#3

Darren's mom gave him a chart of the fruits he needs to buy. The chart has 3 oranges and 6 grapes. Which bar graph corresponds to what Darren needs to buy?

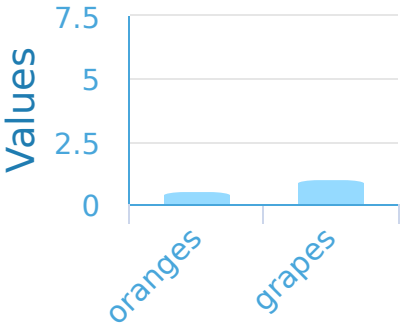

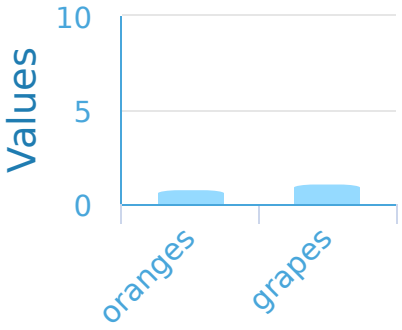

Show your work

TeachMe, Inc. ©2025 All rights reserved.

#4

Ryan loves making graphs. At the sphere store he saw 10 disco balls and 3 globes. Which bar graph corresponds to what Ryan saw?

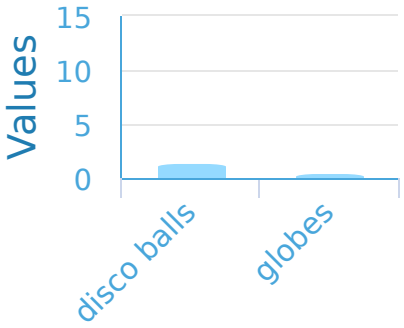

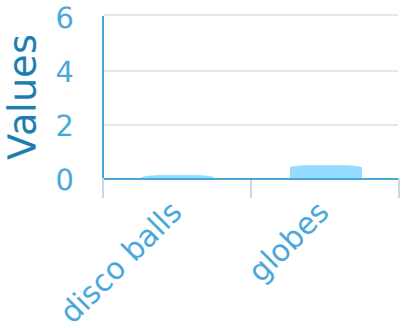

Show your work

#5

Madison is doing inventory at her sporting goods store. She saw 9 whistles and 6 tricycles. Which bar graph corresponds to what Madison saw?

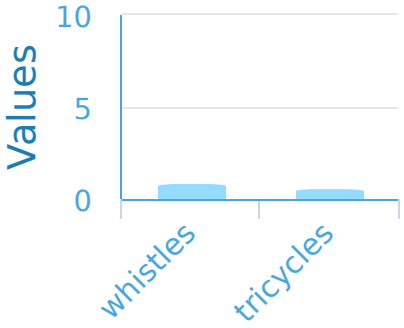

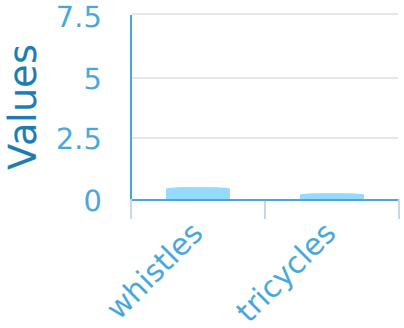

Show your work

#6

In the school gym Jackson saw 6 disco balls and 9 soccer balls. Which bar graph corresponds to what Jackson saw?

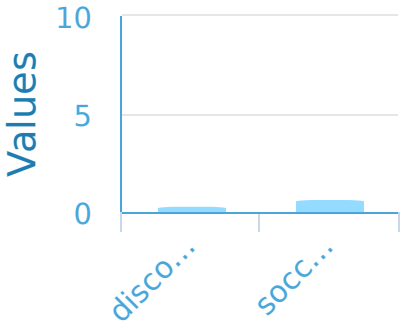

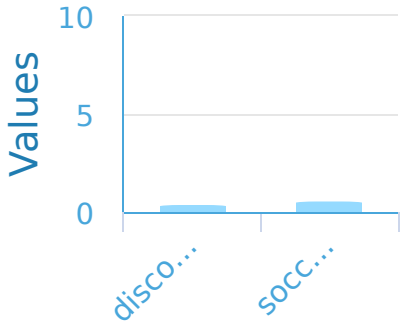

Show your work

TeachMe, Inc. ©2025 All rights reserved.

#7

Lauren likes toy vehicles and made a chart of the ones she owns. There are 5 planes and 9 fire trucks. Which bar graph corresponds to the toys Lauren has?

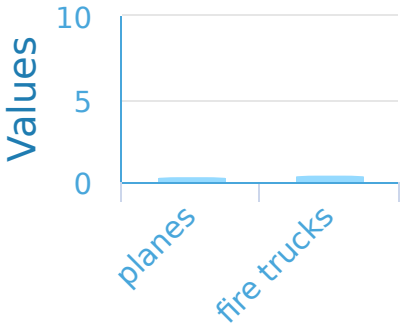

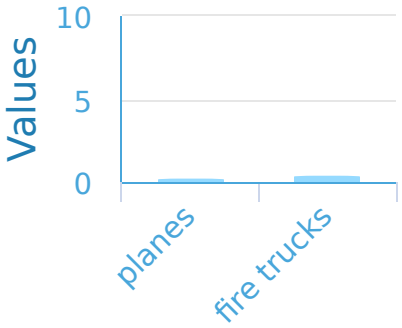

Show your work

#8

Joshua is doing inventory at his sporting goods store. He saw 6 whistles and 7 basketballs. Which bar graph corresponds to what Joshua saw?

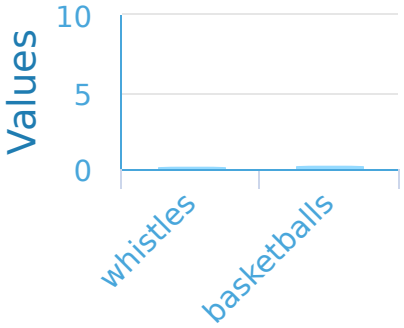

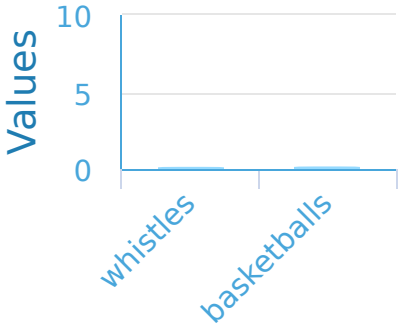

Show your work

#9

Abigail's mom gave her a chart of the fruits she needs to buy. The chart has 5 grapes and 1 banana. Which bar graph corresponds to what Abigail needs to buy?

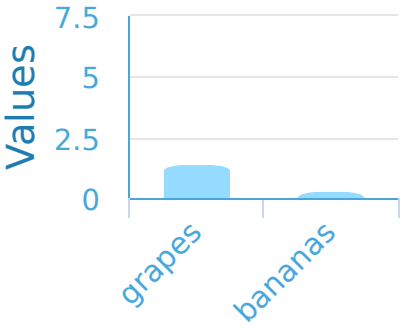

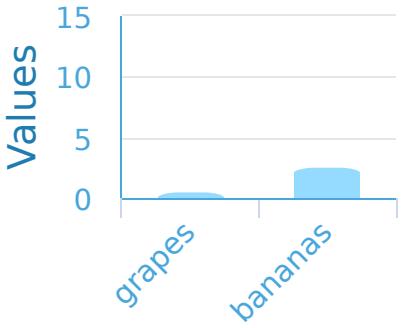

Show your work

TeachMe, Inc. ©2025 All rights reserved.

#10

At the zoo Zoe saw 4 sharks and 1 elephant. Which bar graph corresponds to what Zoe saw?

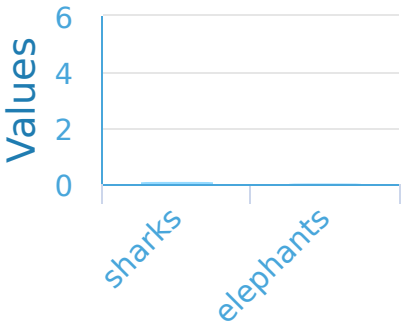

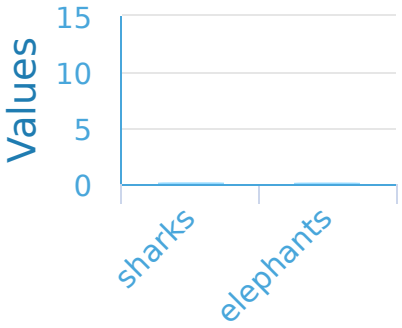

Show your work

#11

In Dylan's kitchen there are 4 plates and 8 bowls. Which bar graph corresponds to the contents of the kitchen?

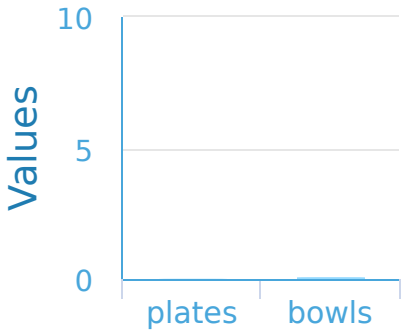

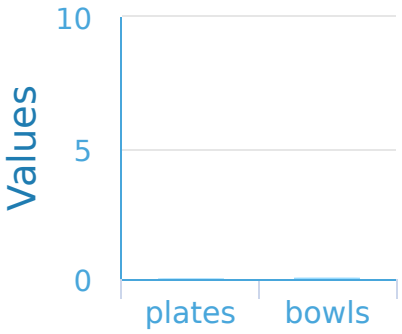

Show your work

#12

Gabriel likes toy vehicles and made a chart of the ones he owns. There are 6 planes and 10 fire trucks. Which bar graph corresponds to the toys Gabriel has?

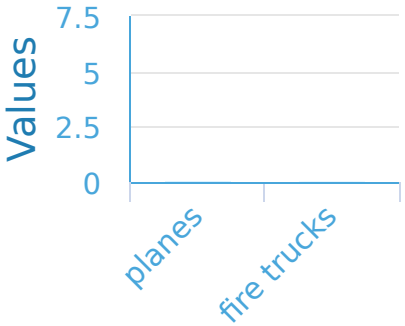

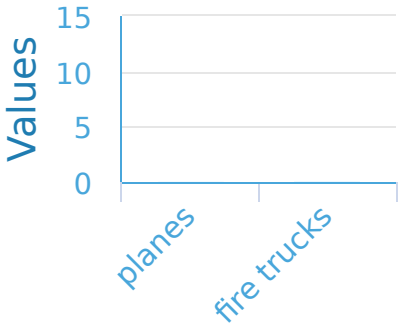

Show your work

TeachMe, Inc. ©2025 All rights reserved.

Question	Answer
#1	choice 2
#2	choice 1
#3	choice 1
#4	choice 1
#5	choice 1
#6	choice 2
#7	choice 2
#8	choice 2
#9	choice 1
#10	choice 1
#11	choice 2
#12	choice 2

TeachMe, Inc. ©2025 All rights reserved.