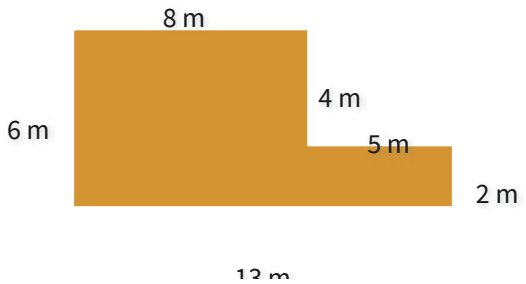

#1

What is the area of this figure?

- 72 m^2
- 58 m^2
- 59 m^2
- 57 m^2

Show your work

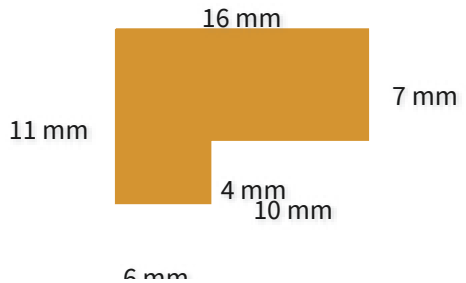

#2

What is the area of this figure?

- 158 mm^2
- 170 mm^2
- 161 mm^2
- 136 mm^2

Show your work

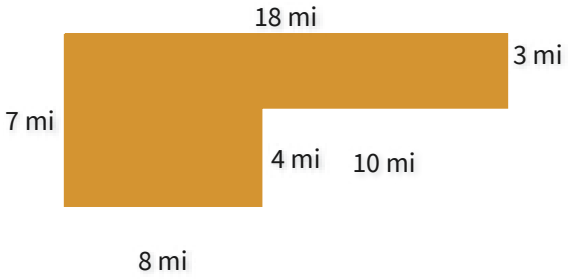

#3

What is the area of this figure?

$\square$ mi^2

Show your work

TeachMe, Inc. ©2025 All rights reserved.

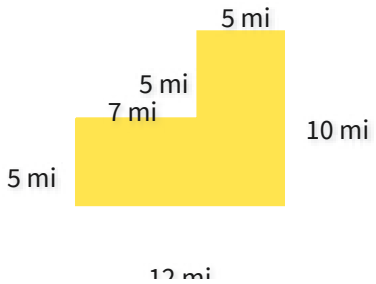

#4

What is the area of this figure?

- 80 mi^2
- 102 mi^2
- 69 mi^2
- 85 mi^2

Show your work

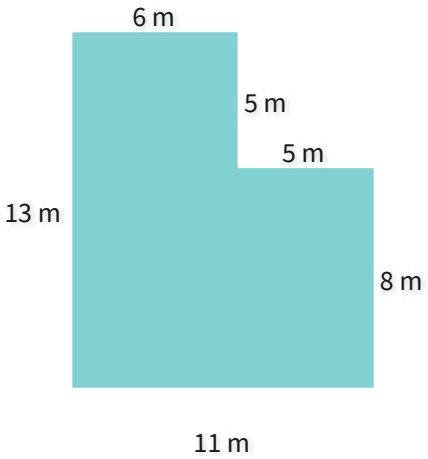

#5

What is the area of this figure?

$\square$ m^2

Show your work

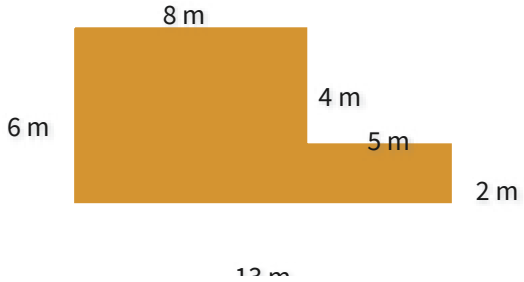

#6

What is the area of this figure?

- 72 m^2
- 58 m^2
- 59 m^2
- 57 m^2

Show your work

TeachMe, Inc. ©2025 All rights reserved.

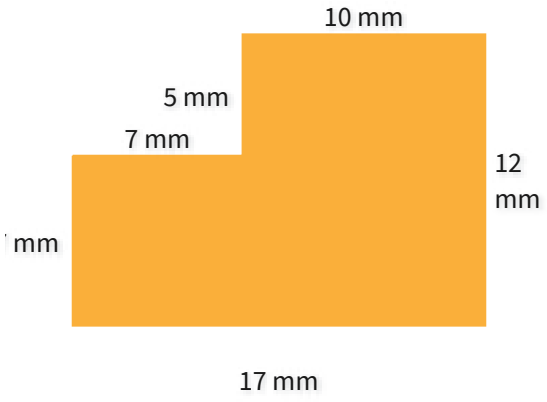

#7

What is the area of this figure?

$\square$ mm^2

Show your work

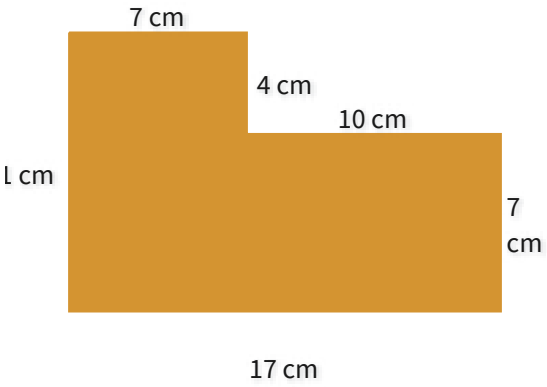

#8

What is the area of this figure?

$\square$ cm^2

Show your work

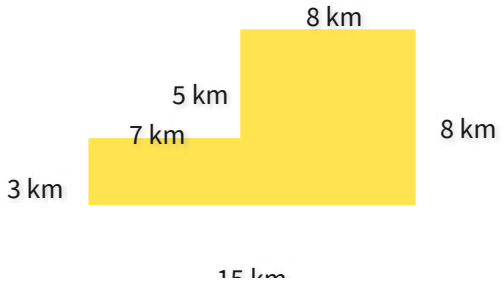

#9

What is the area of this figure?

- ○ 71 km^2
- ○ 85 km^2
- ○ 64 km^2
- ○ 93 km^2

Show your work

TeachMe, Inc. ©2025 All rights reserved.

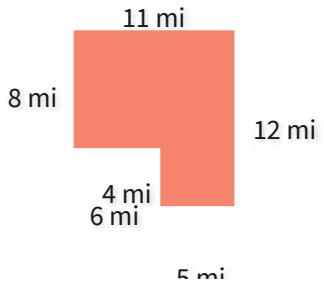

#10

What is the area of this figure?

- 109 mi^2
- 78 mi^2
- 108 mi^2
- 135 mi^2

Show your work

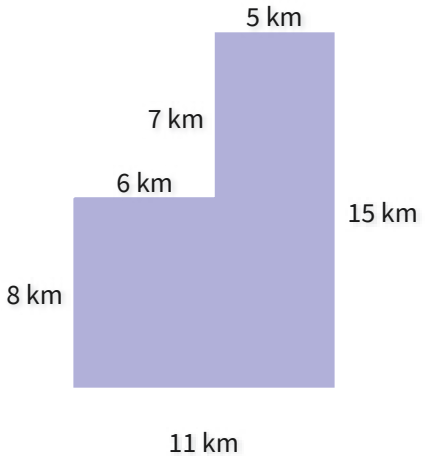

#11

What is the area of this figure?

km^2

Show your work

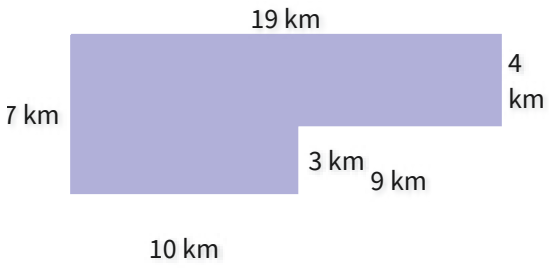

#12

What is the area of this figure?

km^2

Show your work

TeachMe, Inc. ©2025 All rights reserved.

Question	Answer
#1	choice 2
#2	choice 4
#3	86
#4	choice 4
#5	118
#6	choice 2
#7	169
#8	147
#9	choice 2
#10	choice 3
#11	123
#12	106

TeachMe, Inc. ©2025 All rights reserved.