Name:

#1

What is $20 + 9$?

11 920 29 209

Show your work

#2

What is $20 + 3$?

17 23 203 320

Show your work

#3

What is $20 + 2$?

Show your work

TeachMe, Inc. ©2025 All rights reserved.

#4

What is $20 + 4$?

Show your work

#5

What is $30 + 8$?

830 38 22 308

Show your work

#6

What is $20 + 3$?

203 320 23 17

Show your work

TeachMe, Inc. ©2025 All rights reserved.

#7

What is $10 + 5$?

105 15 510 5

Show your work

#8

What is $30 + 2$?

Show your work

#9

What is $10 + 2$?

Show your work

TeachMe, Inc. ©2025 All rights reserved.

#10

What is $10 + 8$?

108 2 18 810

Show your work

#11

What is $10 + 2$?

Show your work

#12

What is $30 + 9$?

309 21 39 930

Show your work

TeachMe, Inc. ©2025 All rights reserved.

Question	Answer
#1	choice 3
#2	choice 2
#3	22
#4	24
#5	choice 2
#6	choice 3
#7	choice 2
#8	32
#9	12
#10	choice 3
#11	12
#12	choice 3

TeachMe, Inc. ©2025 All rights reserved.