#1

Round 19 to the nearest 10.

50 30 10 20

Show your work

#2

Round 43 to the nearest 10.

70 20 40 10

Show your work

#3

Round 48 to the nearest 10.

50 70 30 40

Show your work

TeachMe, Inc. ©2025 All rights reserved.

#4

Round 66 to the nearest 10.

Show your work

#5

Round 41 to the nearest 10.

30 20 70 40

Show your work

#6

Round 57 to the nearest 10.

60 90 40 50

Show your work

TeachMe, Inc. ©2025 All rights reserved.

#7

Round 55 to the nearest 10.

Show your work

#8

Round 99 to the nearest 10.

Show your work

#9

Round 49 to the nearest 10.

Show your work

TeachMe, Inc. ©2025 All rights reserved.

#10

Round 16 to the nearest 10.

Show your work

#11

Round 9 to the nearest 10.

Show your work

#12

Round 16 to the nearest 10.

0 20 30 40

Show your work

TeachMe, Inc. ©2025 All rights reserved.

Question	Answer
#1	choice 4
#2	choice 3
#3	choice 1
#4	70
#5	choice 4
#6	choice 1
#7	60
#8	100
#9	50
#10	20
#11	10
#12	choice 2

TeachMe, Inc. ©2025 All rights reserved.