#1

Estimate the product. Round the first factor to the nearest 10, and then multiply:

$$21 \times 9$$

$\square$

Show your work

#2

Estimate the product. Round the first factor to the nearest 10, and then multiply:

$$17 \times 8$$

$\square$

Show your work

#3

Estimate the product. Round the first factor to the nearest 10, and then multiply:

$$25 \times 5$$

$\square$

Show your work

TeachMe, Inc. ©2025 All rights reserved.

#4

Estimate the product. Round the first factor to the nearest 10, and then multiply:

$$25 \times 8$$

- 290
- 280
- 270
- 240

Show your work

#5

Estimate the product. Round the first factor to the nearest 10, and then multiply:

$$30 \times 4$$

- 160
- 150
- 140
- 120

Show your work

#6

Estimate the product. Round the first factor to the nearest 10, and then multiply:

$$19 \times 2$$

Show your work

TeachMe, Inc. ©2025 All rights reserved.

#7

Estimate the product. Round the first factor to the nearest 10, and then multiply:

$$20 \times 2$$

- 20
- 40
- 30
- 60

Show your work

#8

Estimate the product. Round the first factor to the nearest 10, and then multiply:

$$21 \times 8$$

- 190
- 160
- 130
- 140

Show your work

#9

Estimate the product. Round the first factor to the nearest 10, and then multiply:

$$11 \times 2$$

Show your work

TeachMe, Inc. ©2025 All rights reserved.

#10

Estimate the product. Round the first factor to the nearest 10, and then multiply:

$$17 \times 2$$

- 40
- 60
- 20
- 10

Show your work

#11

Estimate the product. Round the first factor to the nearest 10, and then multiply:

$$28 \times 8$$

Show your work

#12

Estimate the product. Round the first factor to the nearest 10, and then multiply:

$$18 \times 7$$

Show your work

TeachMe, Inc. ©2025 All rights reserved.

Question	Answer
#1	180
#2	160
#3	150
#4	choice 4
#5	choice 4
#6	40
#7	choice 2
#8	choice 2
#9	20
#10	choice 1
#11	240
#12	140

TeachMe, Inc. ©2025 All rights reserved.