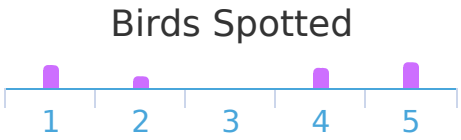

#1

Savannah takes people on bird watching tours. She records the number of birds that each person sees. How many people went on the bird watching tour?

_____ person(s)

Show your work

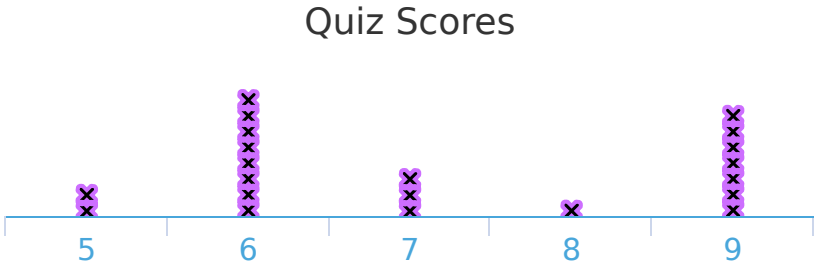

#2

A teacher recorded the scores on a quiz. How many students took the quiz?

- 16
- 21
- 18
- 24

Show your work

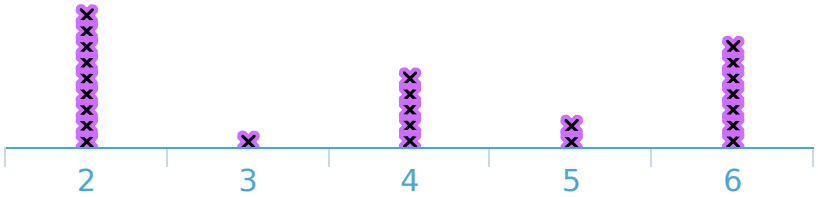

#3

Alexa serves sushi at a party and records how many pieces each person eats. How many pieces did the greatest number of people eat?

- 2
- 5
- 1
- 3

Show your work

TeachMe, Inc. ©2025 All rights reserved.

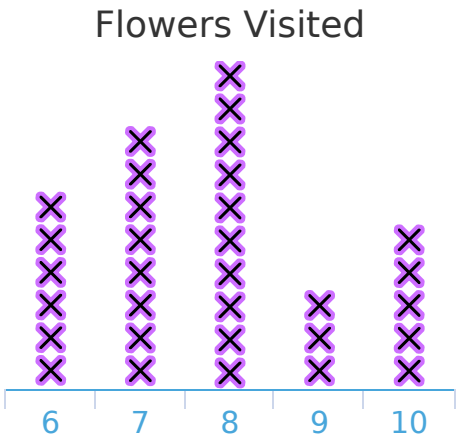

#4

Caden is studying bees. He records how many flowers each bee visits before returning to the hive. How many bees did Caden record?

☐ bee(s)

Show your work

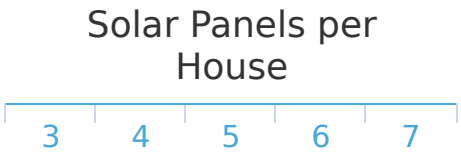

#5

Chloe is recording how many solar panels are on each house in her neighbourhood. How many solar panels were on the least number of houses?

Solar Panels: ☐

Show your work

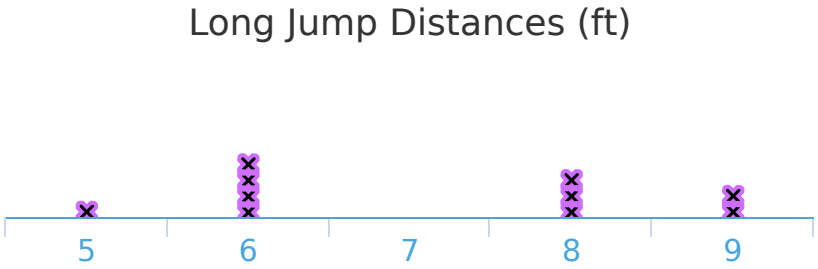

#6

Coach Nathan records the long jump distances for each student. What distance did the greatest number of students get?

- ○ 6
- ○ 3
- ○ 4
- ○ 9

Show your work

TeachMe, Inc. ©2025 All rights reserved.

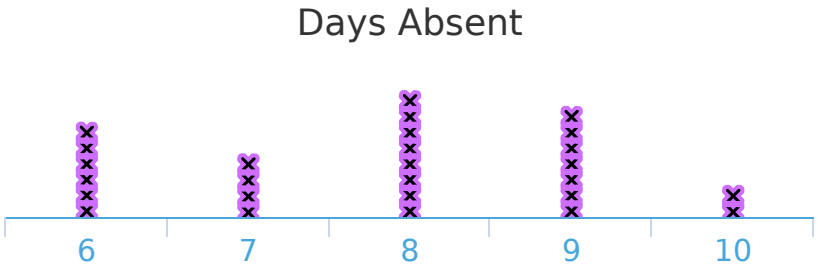

#7

Zachary is a teacher and records the number of days that each of his students are absent. How many students are in the class?

- 32
- 23
- 18
- 27

Show your work

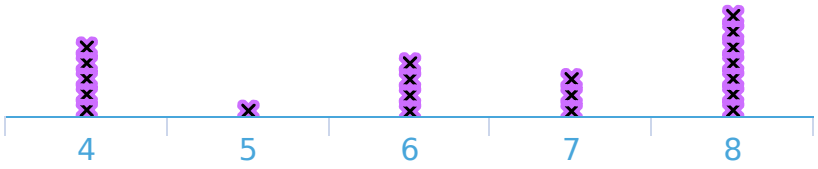

#8

Alexa is recording how many solar panels are on each house in her neighbourhood. How many solar panels were on the least number of houses?

- 5
- 7
- 2
- 3

Show your work

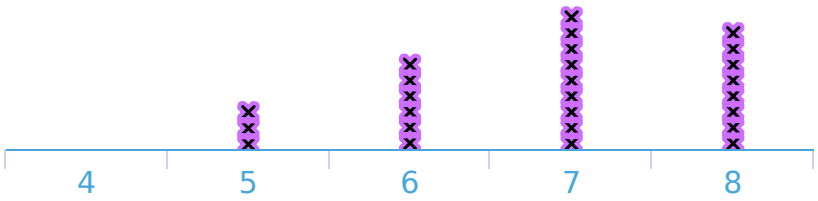

#9

A teacher recorded the scores on a quiz. Which score did the least number of people receive?

- 5
- 2
- 3
- 4

Show your work

TeachMe, Inc. ©2025 All rights reserved.

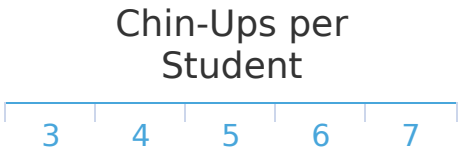

#10

Coach Madison records the number of chin-ups done by each student. How many chin-ups did the least number of students get?

Chin-Ups: ☐

Show your work

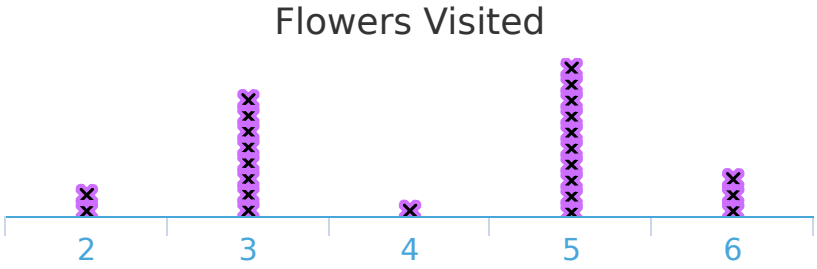

#11

Zachary is studying bees. He records how many flowers each bee visits before returning to the hive. How many flowers did the least number of bees visit?

- 3
- 1
- 4
- 7

Show your work

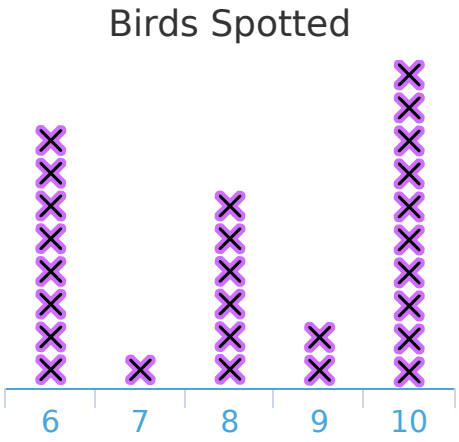

#12

Isabelle takes people on bird watching tours. She records the number of birds that each person sees. How many birds did the greatest number of people see?

Birds: ☐

Show your work

TeachMe, Inc. ©2025 All rights reserved.

Question	Answer
#1	28
#2	21
#3	2
#4	32
#5	4
#6	6
#7	27
#8	5
#9	4
#10	7
#11	4
#12	10

TeachMe, Inc. ©2025 All rights reserved.