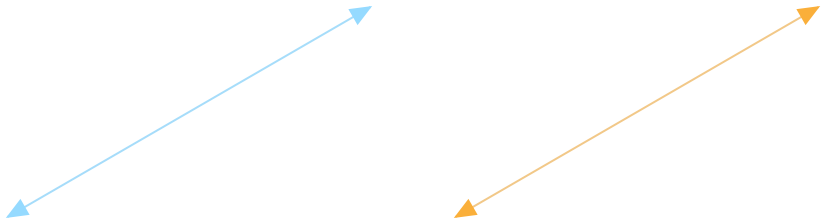

#1

Do these lines appear perpendicular?

○ Yes ○ No

Show your work

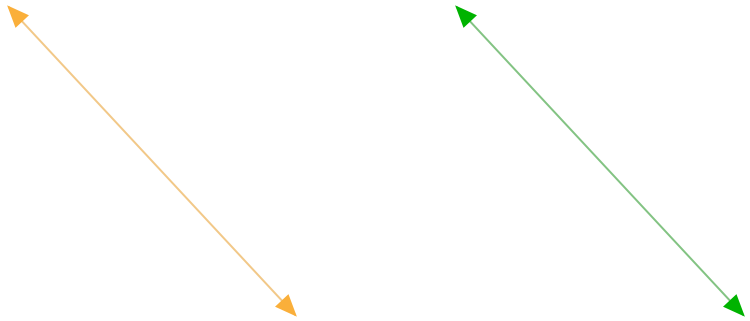

#2

Are these lines intersecting?

○ Yes ○ No

Show your work

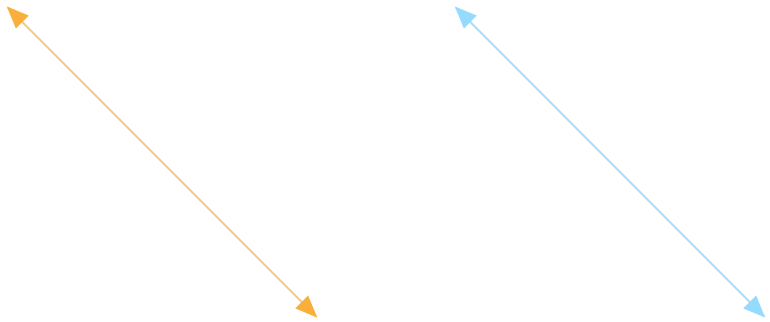

#3

Do these lines appear perpendicular?

○ Yes ○ No

Show your work

TeachMe, Inc. ©2025 All rights reserved.

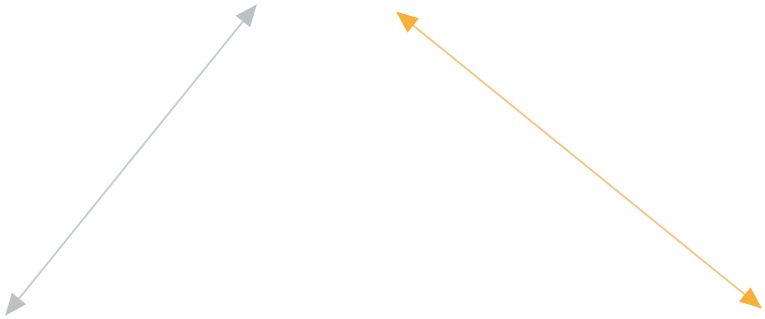

#4

Are these lines intersecting?

○ Yes ○ No

Show your work

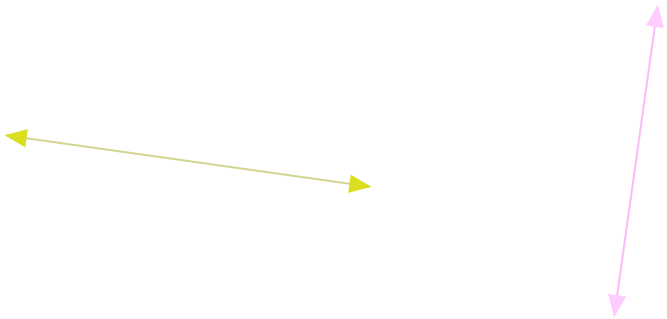

#5

Do these lines appear parallel?

○ No ○ Yes

Show your work

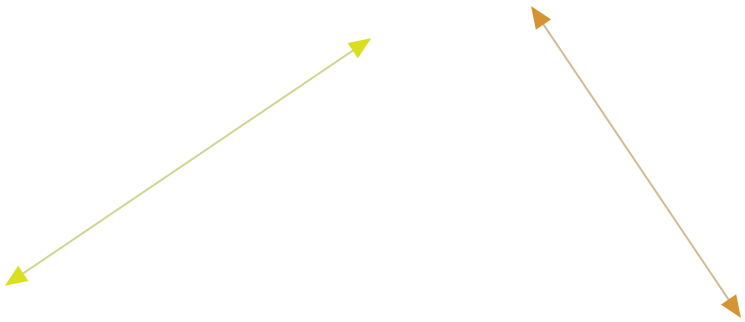

#6

Are these lines intersecting?

○ Yes ○ No

Show your work

TeachMe, Inc. ©2025 All rights reserved.

#7

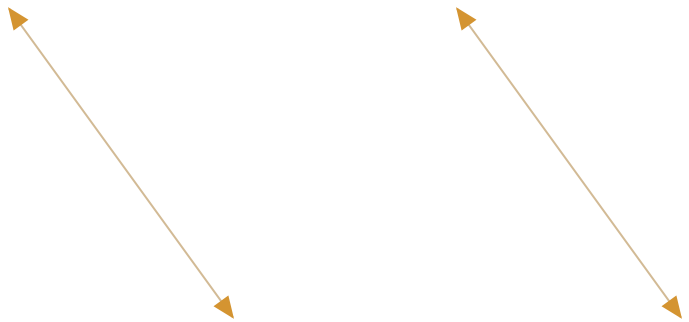

Do these lines appear parallel?

○ No ○ Yes

Show your work

#8

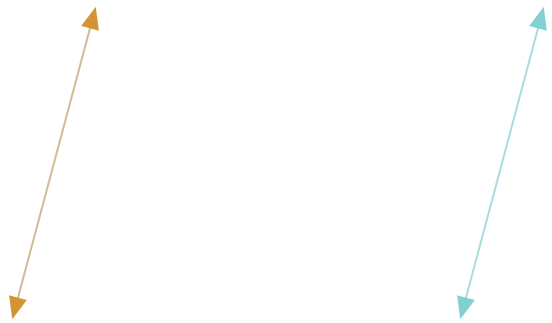

Do these lines appear perpendicular?

○ No ○ Yes

Show your work

#9

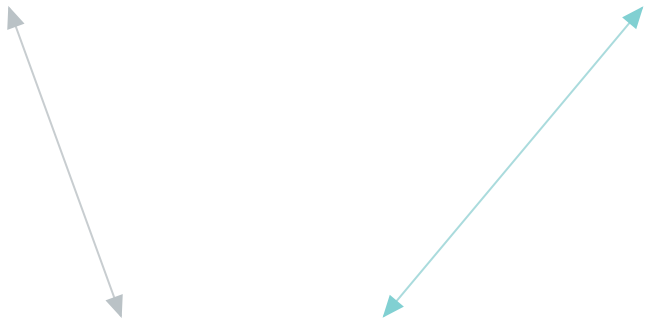

Are these lines intersecting?

○ Yes ○ No

Show your work

TeachMe, Inc. ©2025 All rights reserved.

#10

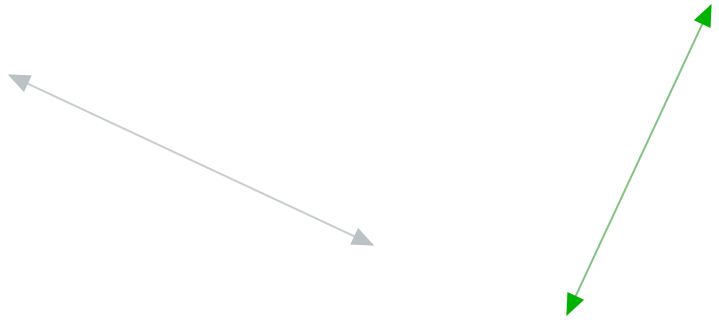

Are these lines intersecting?

No Yes

Show your work

#11

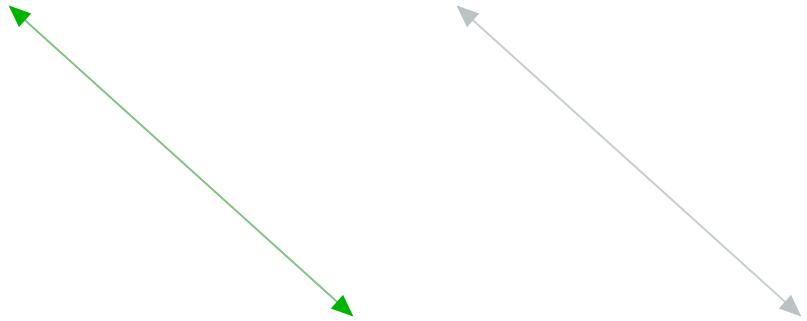

Do these lines appear parallel?

Yes No

Show your work

#12

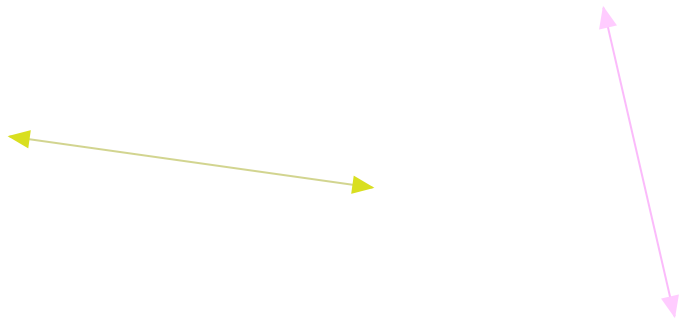

Do these lines appear parallel?

Yes No

Show your work

TeachMe, Inc. ©2025 All rights reserved.

Question	Answer
#1	choice 2
#2	choice 2
#3	choice 2
#4	choice 1
#5	choice 1
#6	choice 1
#7	choice 2
#8	choice 1
#9	choice 1
#10	choice 2
#11	choice 1
#12	choice 2

TeachMe, Inc. ©2025 All rights reserved.