#1

Round 87 to the nearest 10.

120 60 100 90

Show your work

#2

Round 74 to the nearest 10.

Show your work

#3

Round 61 to the nearest 10.

90 70 60 30

Show your work

TeachMe, Inc. ©2025 All rights reserved.

#4

Round 39 to the nearest 10.

20 50 40 10

Show your work

#5

Round 72 to the nearest 10.

Show your work

#6

Round 99 to the nearest 10.

Show your work

TeachMe, Inc. ©2025 All rights reserved.

#7

Round 66 to the nearest 10.

Show your work

#8

Round 77 to the nearest 10.

Show your work

#9

Round 55 to the nearest 10.

Show your work

TeachMe, Inc. ©2025 All rights reserved.

#10

Round 31 to the nearest 10.

40 60 0 30

Show your work

#11

Round 31 to the nearest 10.

40 60 0 30

Show your work

#12

Round 8 to the nearest 10.

40 30 10 0

Show your work

TeachMe, Inc. ©2025 All rights reserved.

Question	Answer
#1	choice 4
#2	70
#3	choice 3
#4	choice 3
#5	70
#6	100
#7	70
#8	80
#9	60
#10	choice 4
#11	choice 4
#12	choice 3

TeachMe, Inc. ©2025 All rights reserved.