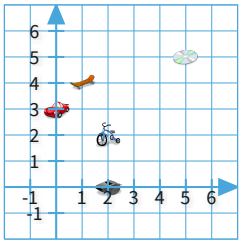

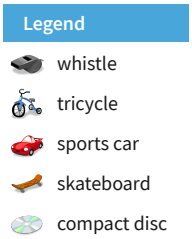

#1

How far is it from the whistle to the tricycle?

- 2 units
- 0 units
- 1 units
- 3 units

Show your work

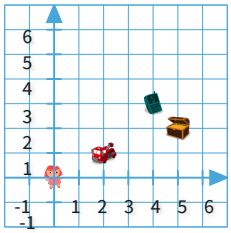

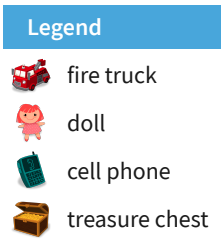

#2

Where is the fire truck?

- (4,3)
- (0,0)
- (2,1)
- (5,2)

Show your work

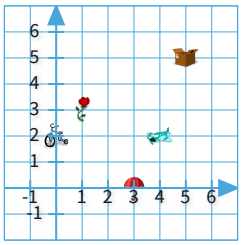

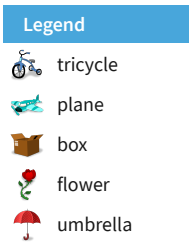

#3

How far is it from the tricycle to the plane?

- 5 units
- 1 units
- 7 units
- 4 units

Show your work

TeachMe, Inc. ©2025 All rights reserved.

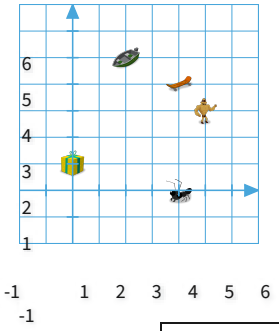

#4

How far is it from the skateboard to the ant?

Legend

- skateboard
- ant
- boat
- action figure
- present

[ ] units

Show your work

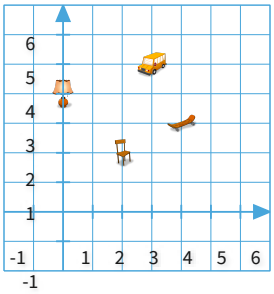

#5

Where is the lamp?

Legend

- lamp
- chair
- bus
- skateboard

([ ] , [ ])

Show your work

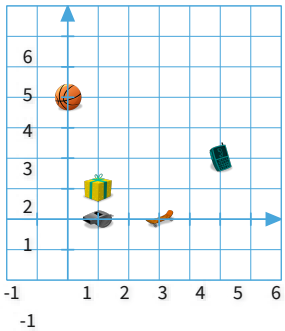

#6

Julia walked from the skateboard to the whistle and then from the whistle to the present. How far did Julia walk in all?

Legend

- skateboard
- whistle
- present
- basketball
- cell phone

[ ] units

Show your work

TeachMe, Inc. ©2025 All rights reserved.

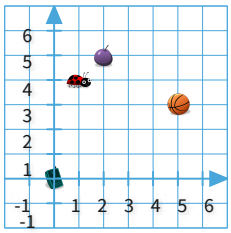

#7

Where is the cell phone?

Legend
- cell phone
- grape
- ladybug
- basketball

- (1,4)
- (5,3)
- (0,0)
- (2,5)

Show your work

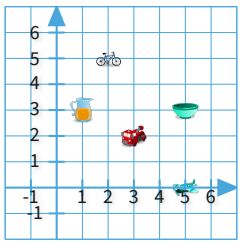

#8

Joshua walked from the plane to the bowl and then from the bowl to the pitcher. How far did Joshua walk in all?

Legend
- plane
- bowl
- pitcher
- bicycle
- fire truck

- 5 units
- 7 units
- 10 units
- 6 units

Show your work

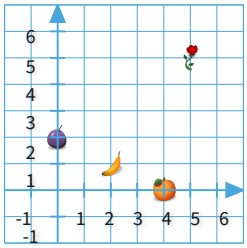

#9

What is at (4, 0)?

Legend
- orange
- flower
- banana
- grape

- banana
- flower
- grape
- orange

Show your work

TeachMe, Inc. ©2025 All rights reserved.

#10

Where is the box?

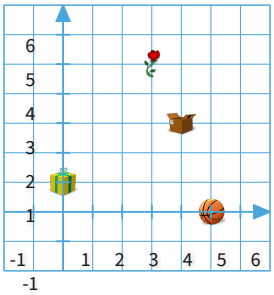

Legend

- box
- basketball
- present
- flower

(_____ , _____)

Show your work

#11

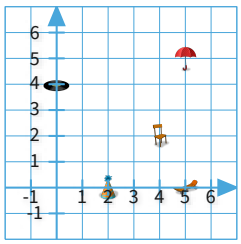

Emily walked from the hat to the skateboard and then from the skateboard to the umbrella. How far did Emily walk in all?

Legend

- hat
- skateboard
- umbrella
- chair
- record

- ○ 6 units
- ○ 7 units
- ○ 8 units
- ○ 5 units

Show your work

#12

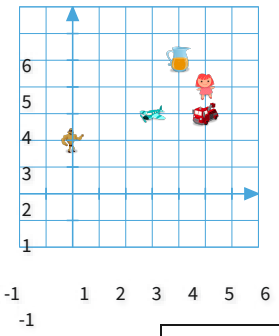

William walked from the doll to the fire truck and then from the fire truck to the plane. How far did William walk in all?

Legend

- doll
- fire truck
- plane
- pitcher
- action figure

_____ units

Show your work

TeachMe, Inc. ©2025 All rights reserved.

Question	Answer
#1	choice 1
#2	choice 3
#3	choice 4
#4	4
#5	0, 4
#6	3
#7	choice 3
#8	choice 2
#9	choice 4
#10	4, 3
#11	choice 3
#12	3

TeachMe, Inc. ©2025 All rights reserved.