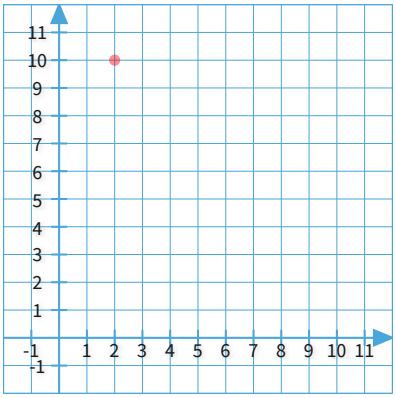

#1

You start at (2, 10). You move right 5 units and down 8 units. Where do you end?

Show your work

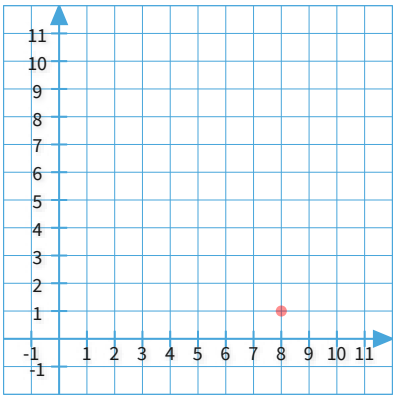

#2

You start at (8, 1). You move right 2 units and up 3 units. Where do you end?

Show your work

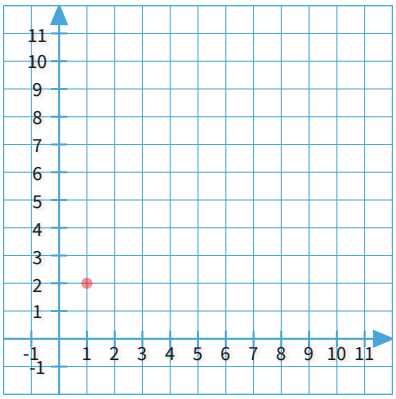

#3

You start at (1, 2). You move right 5 units and down 2 units. Where do you end?

Show your work

TeachMe, Inc. ©2025 All rights reserved.

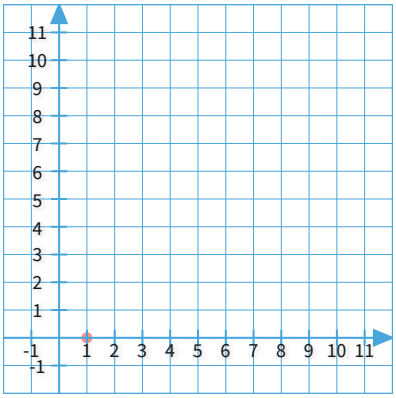

#4

You start at (1, 0). You move right 1 unit and up 8 units. Where do you end?

Show your work

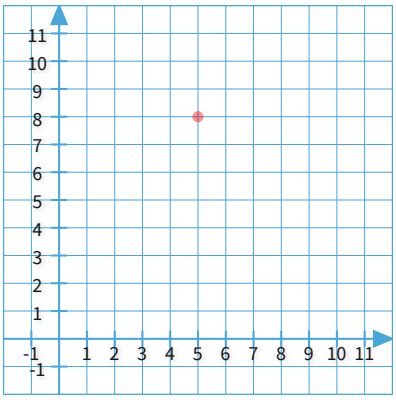

#5

You start at (5, 8). You move left 3 units and down 1 unit. Where do you end?

Show your work

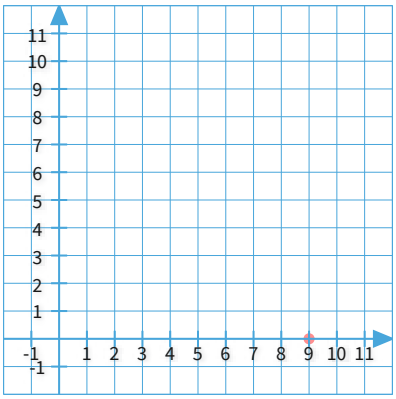

#6

You start at (9, 0). You move left 9 units and up 6 units. Where do you end?

Show your work

TeachMe, Inc. ©2025 All rights reserved.

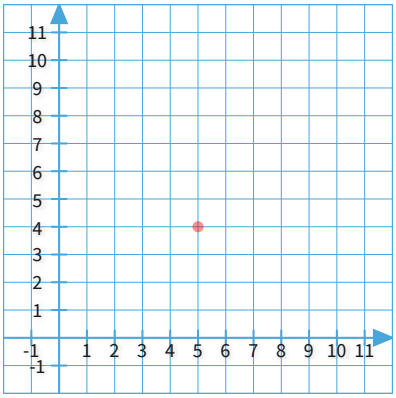

#7

You start at (5, 4). You move right 5 units and up 5 units. Where do you end?

Show your work

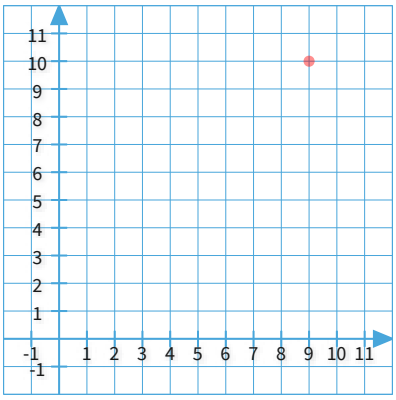

#8

You start at (9, 10). You move left 5 units and down 7 units. Where do you end?

Show your work

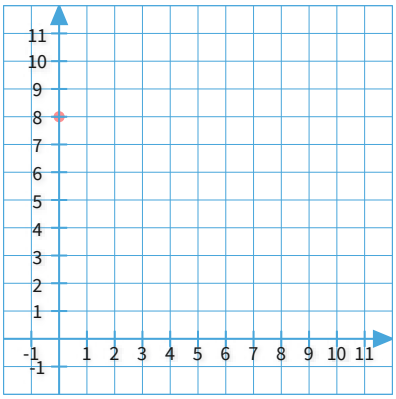

#9

You start at (0, 8). You move right 6 units and down 6 units. Where do you end?

Show your work

TeachMe, Inc. ©2025 All rights reserved.

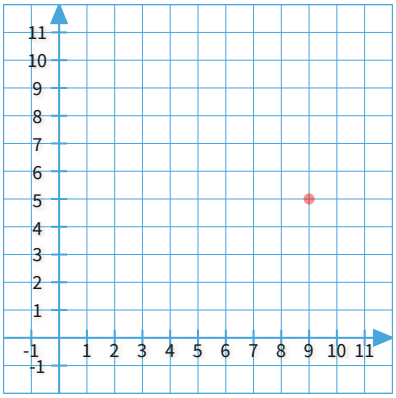

#10

You start at (9, 5). You move left 2 units and down 3 units. Where do you end?

Show your work

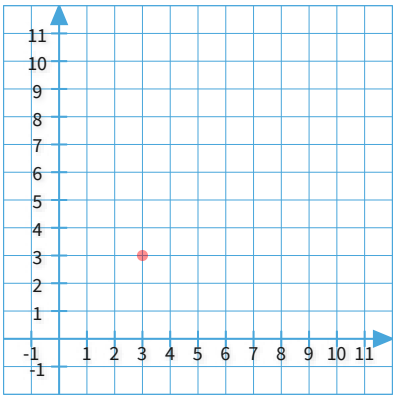

#11

You start at (3, 3). You move left 3 units and down 2 units. Where do you end?

Show your work

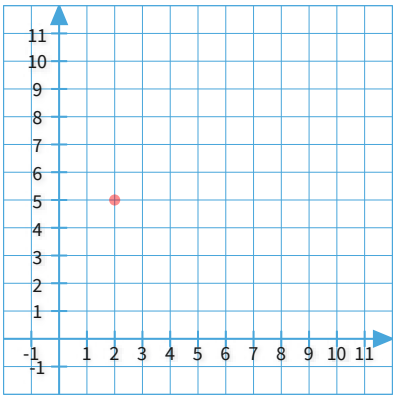

#12

You start at (2, 5). You move right 7 units and up 5 units. Where do you end?

Show your work

TeachMe, Inc. ©2025 All rights reserved.

Question	Answer
#1	[object Object]
#2	[object Object]
#3	[object Object]
#4	[object Object]
#5	[object Object]
#6	[object Object]
#7	[object Object]
#8	[object Object]
#9	[object Object]
#10	[object Object]
#11	[object Object]
#12	[object Object]

TeachMe, Inc. ©2025 All rights reserved.