#1

Simplify by combining like terms

$$6x - 10x - 7x$$

- ○ $-11x$
- ○ $-17x$
- ○ $-8x$
- ○ $-24x$

Show your work

#2

Simplify by combining like terms

$$5x - 3x - 3x$$

Show your work

#3

Simplify by combining like terms

$$5x + 5x + 4x$$

Show your work

TeachMe, Inc. ©2025 All rights reserved.

#4

Simplify by combining like terms

$$7x + 3x + 4x$$

- 25x
- 21x
- 24x
- 14x

Show your work

#5

Simplify by combining like terms

$$2x + 4x$$

Show your work

#6

Simplify by combining like terms

$$8x + 10x + x$$

Show your work

TeachMe, Inc. ©2025 All rights reserved.

#7

Simplify by combining like terms

$$10x + 4x - 8x$$

Show your work

#8

Simplify by combining like terms

$$8x + 3x - 4x$$

Show your work

#9

Simplify by combining like terms

$$2x + 9x - 6x$$

- $5x$
- $-19x$
- $-9x$
- $21x$

Show your work

TeachMe, Inc. ©2025 All rights reserved.

#10

Simplify by combining like terms

$$4x + 2x - 8x$$

Show your work

#11

Simplify by combining like terms

$$x - 2x - 2x$$

Show your work

#12

Simplify by combining like terms

$$3x - 4x - 7x$$

- ○ $-8x$
- ○ $-24x$
- ○ $-18x$
- ○ $-21x$

Show your work

TeachMe, Inc. ©2025 All rights reserved.

Question	Answer
#1	choice 1
#2	-x
#3	14x
#4	choice 4
#5	6x
#6	19x
#7	+6x
#8	+7x
#9	choice 1
#10	-2x
#11	-3x
#12	choice 1

TeachMe, Inc. ©2025 All rights reserved.