#1

What is the mean? Round to one decimal place.

4,2,6,6,6

- 4.8
- 4.1
- 5.8
- 5.1

Show your work

#2

What is the median?

7,9,7,4,5

- 8
- 4
- 5
- 7

Show your work

#3

What is the median?

4,4,2,2,8

- 7
- 4
- 1
- 2

Show your work

TeachMe, Inc. ©2025 All rights reserved.

#4

What is the range?

10,5,9,6,5

Show your work

#5

What is the mode?

4,3,7,8,4

Show your work

#6

What is the range?

10,3,1,3,8

Show your work

TeachMe, Inc. ©2025 All rights reserved.

#7

What is the range?

7,1,9,2,8

- 7
- 8
- 9
- 10

Show your work

#8

What is the mean? Round to one decimal place.

5,4,1,1,3

- 2.6
- 2.2
- 3.4
- 2.8

Show your work

#9

What is the range?

8,1,8,4,1

- 6
- 8
- 10
- 7

Show your work

TeachMe, Inc. ©2025 All rights reserved.

#10

What is the range?

9,1,4,2,6

- 5
- 8
- 9
- 7

Show your work

#11

What is the range?

2,5,9,6,5

Show your work

#12

What is the mode?

7,2,1,5,7

- 8
- 7
- 6
- 10

Show your work

TeachMe, Inc. ©2025 All rights reserved.

Question	Answer
#1	4.8
#2	7
#3	4
#4	5
#5	4
#6	9
#7	8
#8	2.8
#9	7
#10	8
#11	7
#12	7

TeachMe, Inc. ©2025 All rights reserved.