#1

Which of the following are integers?

$1\frac{5}{6}$ 0.083 -4 2

Show your work

#2

Which of the following is a natural number?

10 $1\frac{3}{8}$ 0.286 $1\frac{3}{10}$

Show your work

#3

Which of the following are natural numbers?

1 -11 0.200 14

Show your work

TeachMe, Inc. ©2025 All rights reserved.

#4

Is 12 a whole number?

yes

no

Show your work

#5

Which of the following are integers?

-7 -4 -2 $\frac{1}{3}$

Show your work

#6

Is 0.385 a whole number?

yes

no

Show your work

TeachMe, Inc. ©2025 All rights reserved.

#7

Which of the following is a whole number?

$\frac{7}{8}$ -5 16 $3\frac{1}{2}$

Show your work

#8

Is -10 an integer?

no yes

Show your work

#9

Which of the following are integers?

-15 $\frac{4}{7}$ -6 -10

Show your work

TeachMe, Inc. ©2025 All rights reserved.

#10

Which of the following is a whole number?

$3\frac{1}{2}$ 12 1.077 1.286

Show your work

#11

Which of the following is a whole number?

$\frac{5}{8}$ $\frac{3}{11}$ 8 0.667

Show your work

#12

Is 2 a natural number?

no yes

Show your work

TeachMe, Inc. ©2025 All rights reserved.

Question	Answer
#1	choice 3, choice 4
#2	choice 1
#3	choice 1, choice 4
#4	choice 1
#5	choice 2, choice 1, choice 3
#6	choice 2
#7	choice 3
#8	choice 2
#9	choice 4, choice 3, choice 1
#10	choice 2
#11	choice 3
#12	choice 2

TeachMe, Inc. ©2025 All rights reserved.