#1

What is the opposite of 42?

Show your work

#2

What is the opposite of 31?

31 −31 0

Show your work

#3

What is $|-13|$?

0 13 −13

Show your work

TeachMe, Inc. ©2025 All rights reserved.

#4

What is the opposite of 17?

−17 ○ 17 ○ 0 ○

Show your work

#5

What is the opposite of 37?

37 ○ −37 ○ 0 ○

Show your work

#6

What is the opposite of −30?

−30 ○ 30 ○ 0 ○

Show your work

TeachMe, Inc. ©2025 All rights reserved.

#7

What is the opposite of 44?

Show your work

#8

What is $|44|$?

0

-44

44

Show your work

#9

What is the opposite of 5?

Show your work

TeachMe, Inc. ©2025 All rights reserved.

#10

What is the opposite of 34?

0 −34 34

Show your work

#11

What is the opposite of −27?

Show your work

#12

What is the opposite of 46?

Show your work

TeachMe, Inc. ©2025 All rights reserved.

Question	Answer
#1	-42
#2	choice 2
#3	choice 2
#4	choice 1
#5	choice 2
#6	choice 2
#7	-44
#8	choice 3
#9	-5
#10	choice 2
#11	27
#12	-46

TeachMe, Inc. ©2025 All rights reserved.