Name:

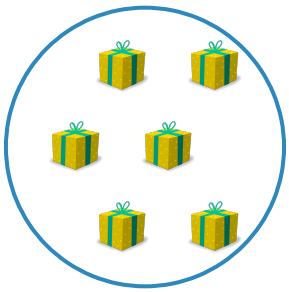

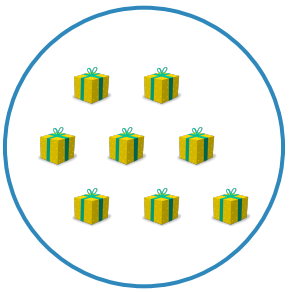

#1

Which group has fewer presents?

Show your work

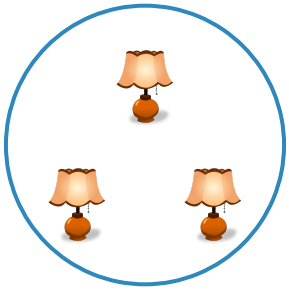

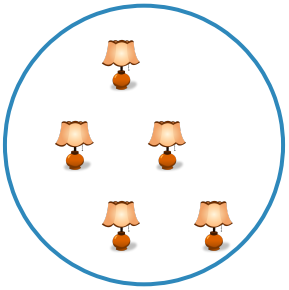

#2

Which group has fewer lamps?

Show your work

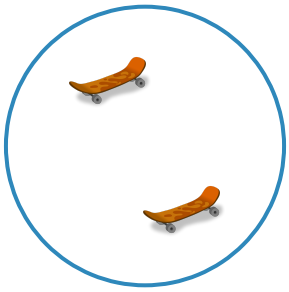

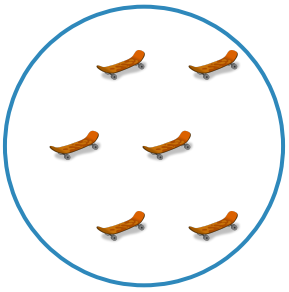

#3

Which group has more skateboards?

Show your work

TeachMe, Inc. ©2025 All rights reserved.

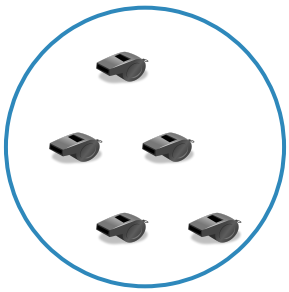

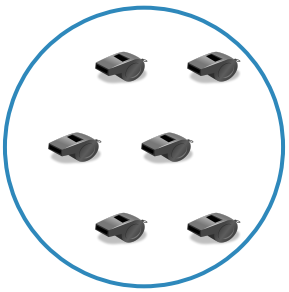

#4

Which group has fewer whistles?

Show your work

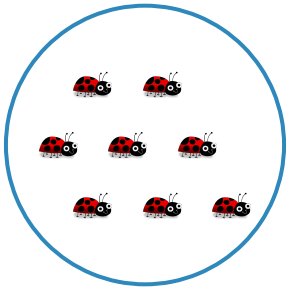

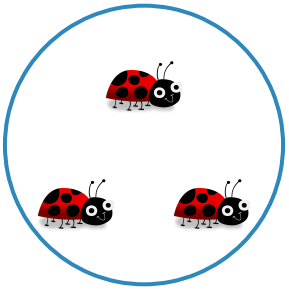

#5

Which group has fewer ladybugs?

Show your work

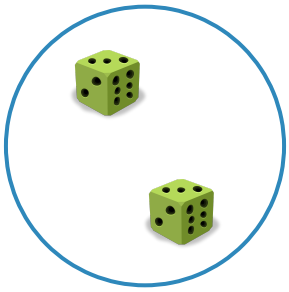

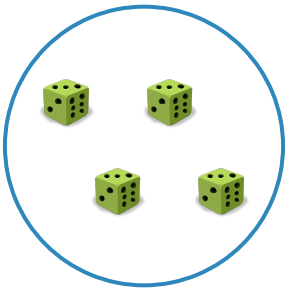

#6

Which group has fewer dice?

Show your work

TeachMe, Inc. ©2025 All rights reserved.

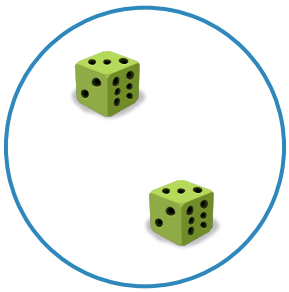

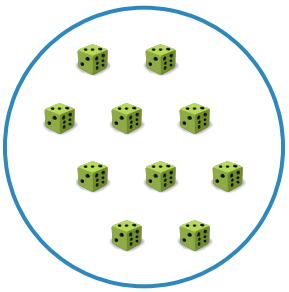

#7

Which group has fewer dice?

Show your work

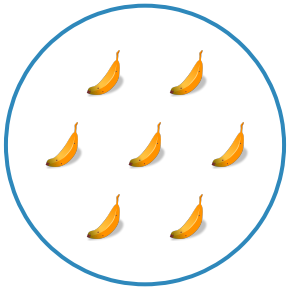

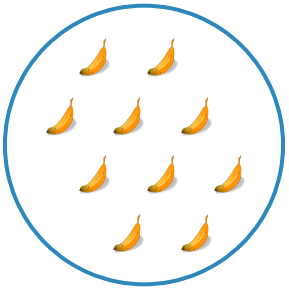

#8

Which group has more bananas?

Show your work

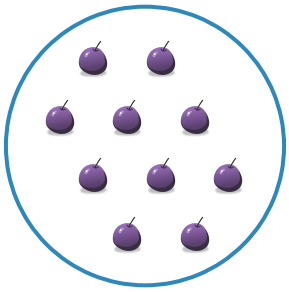

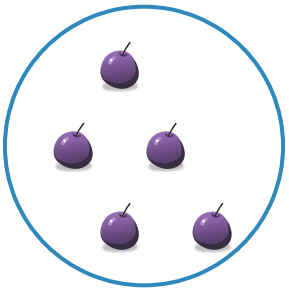

#9

Which group has more grapes?

Show your work

TeachMe, Inc. ©2025 All rights reserved.

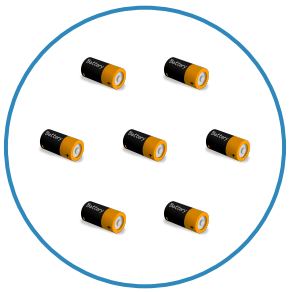

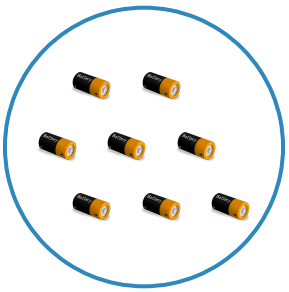

#10

Which group has fewer batteries?

Show your work

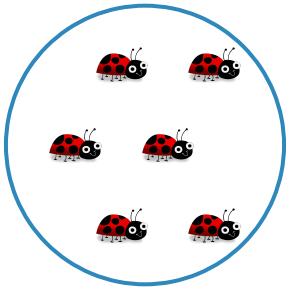

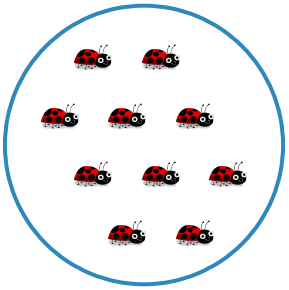

#11

Which group has more ladybugs?

Show your work

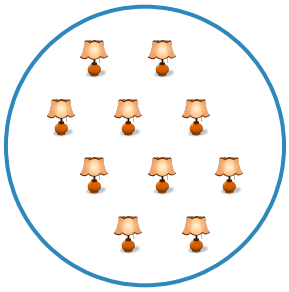

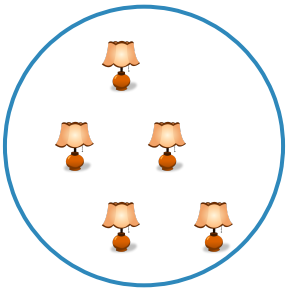

#12

Which group has fewer lamps?

Show your work

TeachMe, Inc. ©2025 All rights reserved.

Question	Answer
#1	choice 1
#2	choice 1
#3	choice 2
#4	choice 1
#5	choice 2
#6	choice 1
#7	choice 1
#8	choice 2
#9	choice 1
#10	choice 1
#11	choice 2
#12	choice 2

TeachMe, Inc. ©2025 All rights reserved.