Name:

#1

How do you make 3?

5 – 1 | 5 – 3 | 3 – 1 | 5 – 2

Show your work

#2

How do you make 5?

4 – 2 | 5 – 2 | 5 – 4 | 5 – 0

Show your work

#3

How do you make 1?

3 – 0 | 5 – 4 | 5 – 0 | 5 – 3

Show your work

TeachMe, Inc. ©2025 All rights reserved.

Name:

#4

How do you make 3?

3 – 0 | 2 – 1 | 3 – 1 | 3 – 2

Show your work

#5

How do you make 2?

2 – 1 | 5 – 1 | 5 – 2 | 5 – 3

Show your work

#6

How do you make 5?

5 – 3 | 5 – 0 | 5 – 1 | 3 – 1

Show your work

TeachMe, Inc. ©2025 All rights reserved.

Name:

#7

How do you make 3?

5 – 2 | 1 – 0 | 5 – 0 | 5 – 1

Show your work

#8

How do you make 3?

3 – 1 | 2 – 1 | 3 – 0 | 3 – 2

Show your work

#9

How do you make 1?

5 – 0 | 5 – 2 | 5 – 4 | 2 – 0

Show your work

TeachMe, Inc. ©2025 All rights reserved.

Name:

#10

How do you make 3?

4 – 1 | 4 – 2 | 3 – 2 | 4 – 3

Show your work

#11

How do you make 4?

5 – 1 | 5 – 4 | 4 – 3 | 5 – 3

Show your work

#12

How do you make 4?

4 – 2 | 4 – 1 | 4 – 0 | 2 – 1

Show your work

TeachMe, Inc. ©2025 All rights reserved.

Question	Answer
#1	choice 4
#2	choice 4
#3	choice 2
#4	choice 1
#5	choice 4
#6	choice 2
#7	choice 1
#8	choice 3
#9	choice 3
#10	choice 1
#11	choice 1
#12	choice 3

TeachMe, Inc. ©2025 All rights reserved.