#1

Which figure shows halves?

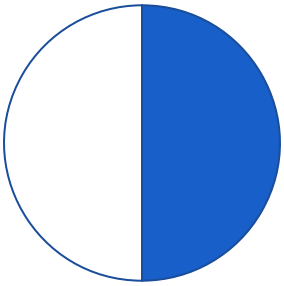

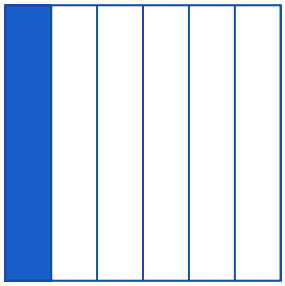

Show your work

#2

Which figure shows thirds?

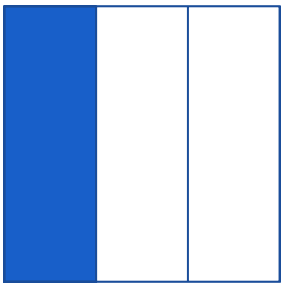

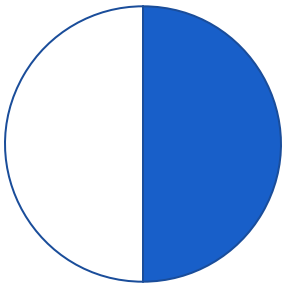

Show your work

#3

Which figure shows fourths?

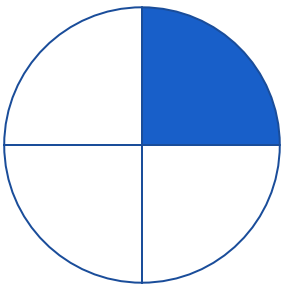

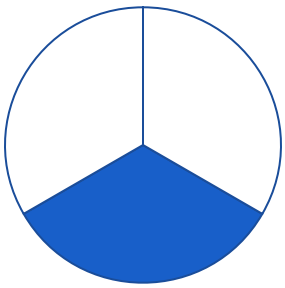

Show your work

TeachMe, Inc. ©2024 All rights reserved.

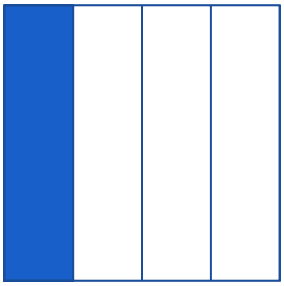

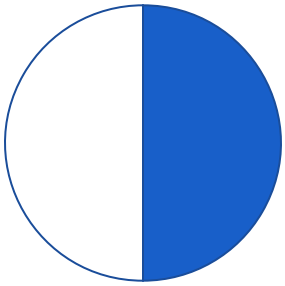

#4

Which figure shows halves?

Show your work

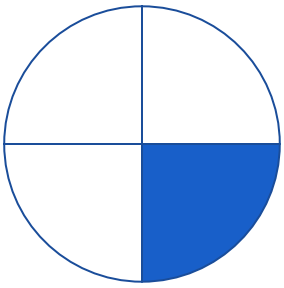

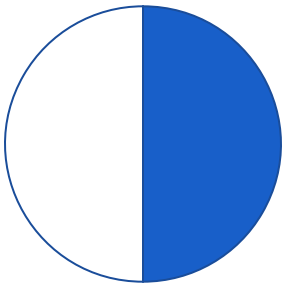

#5

Which figure shows fourths?

Show your work

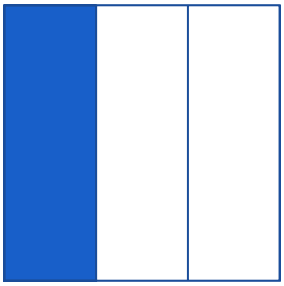

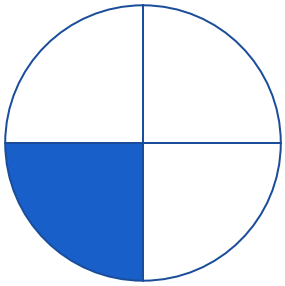

#6

Which figure shows thirds?

Show your work

TeachMe, Inc. ©2024 All rights reserved.

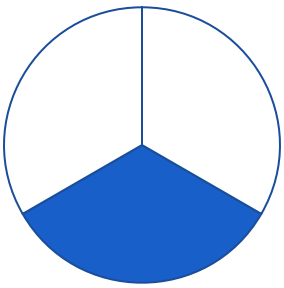

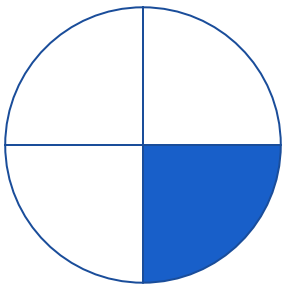

#7

Which figure shows fourths?

Show your work

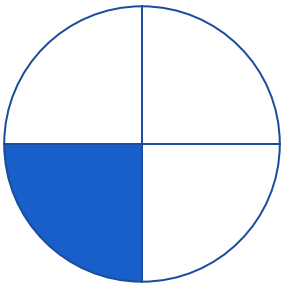

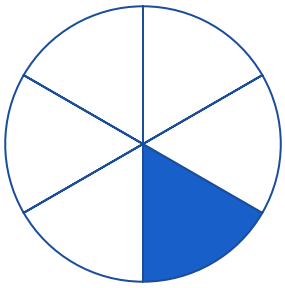

#8

Which figure shows fourths?

Show your work

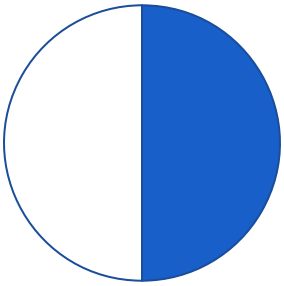

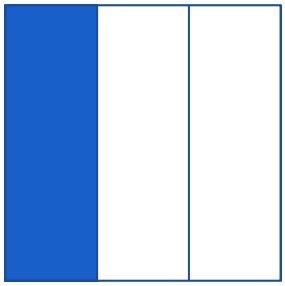

#9

Which figure shows thirds?

Show your work

TeachMe, Inc. ©2024 All rights reserved.

#10

Which figure shows halves?

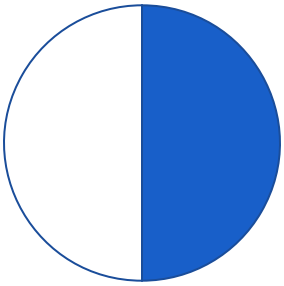

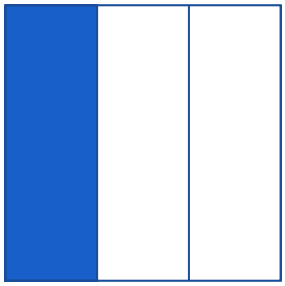

Show your work

#11

Which figure shows halves?

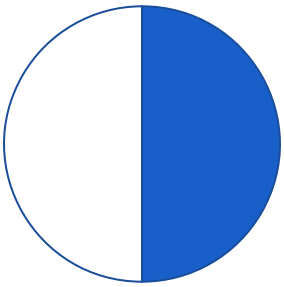

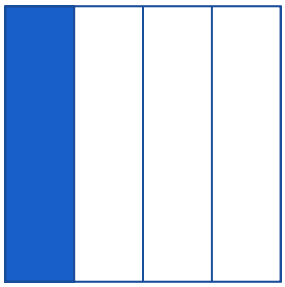

Show your work

#12

Which figure shows thirds?

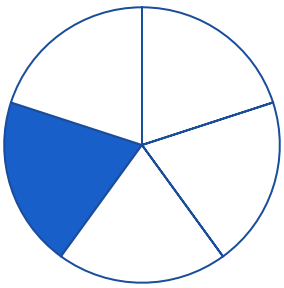

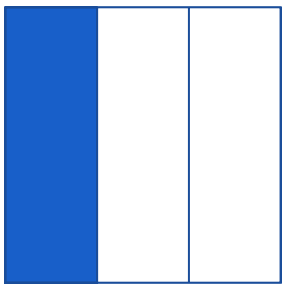

Show your work

TeachMe, Inc. ©2024 All rights reserved.

Question	Answer
#1	choice 1
#2	choice 1
#3	choice 1
#4	choice 2
#5	choice 1
#6	choice 1
#7	choice 2
#8	choice 1
#9	choice 2
#10	choice 1
#11	choice 1
#12	choice 2

TeachMe, Inc. ©2024 All rights reserved.