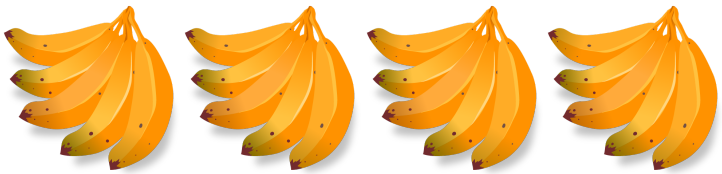

#1

How many bananas are there? Count by fives.

Total: ☐

Show your work

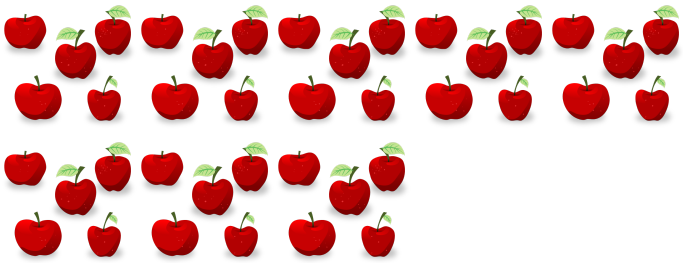

#2

How many red apples are there? Count by fives.

Total: ☐

Show your work

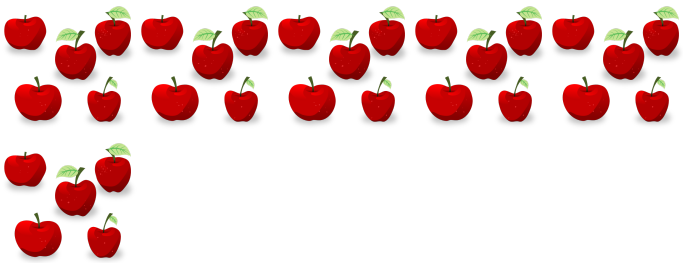

#3

How many red apples are there? Count by fives.

Total: ☐

Show your work

TeachMe, Inc. ©2024 All rights reserved.

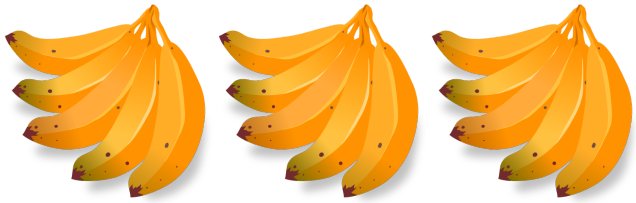

#4

How many bananas are there? Count by fives.

- 15
- 30
- 20
- 45

Show your work

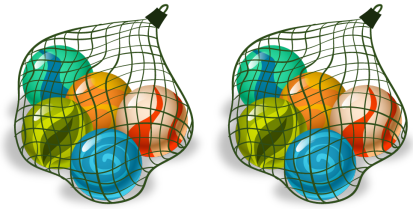

#5

How many marbles are there? Count by fives.

- 40
- 10
- 15
- 50

Show your work

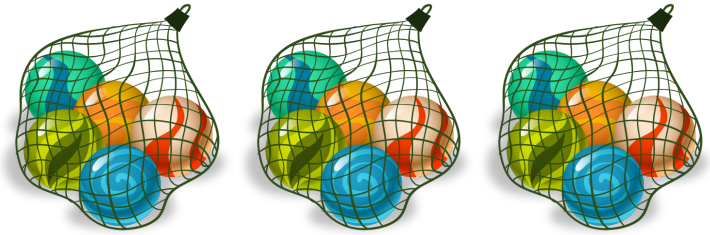

#6

How many marbles are there? Count by fives.

Total: ☐

Show your work

TeachMe, Inc. ©2024 All rights reserved.

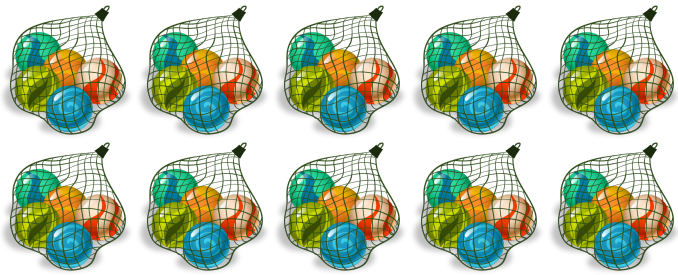

#7

How many marbles are there? Count by fives.

Total: ☐

Show your work

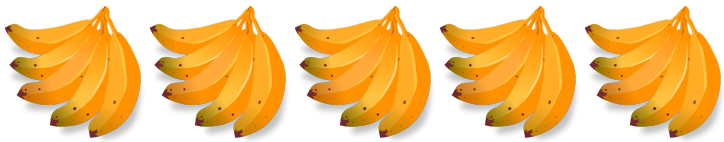

#8

How many bananas are there? Count by fives.

Total: ☐

Show your work

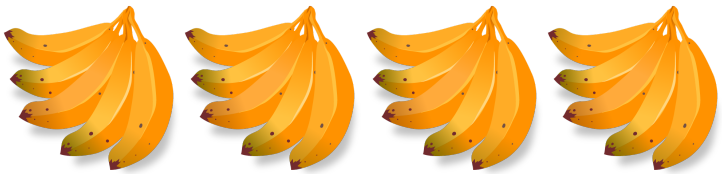

#9

How many bananas are there? Count by fives.

Total: ☐

Show your work

TeachMe, Inc. ©2024 All rights reserved.

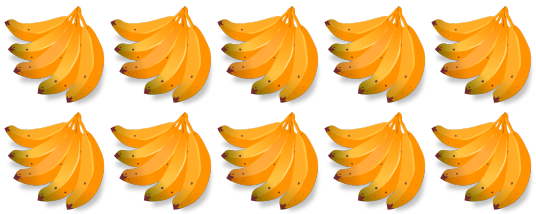

#10

How many bananas are there? Count by fives.

- 25
- 50
- 15
- 5

Show your work

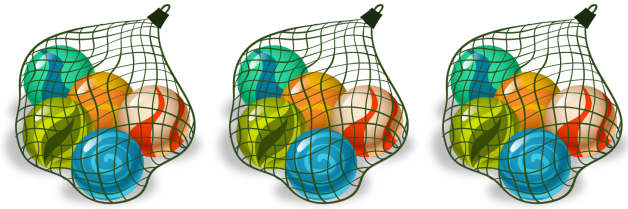

#11

How many marbles are there? Count by fives.

- 15
- 40
- 10
- 30

Show your work

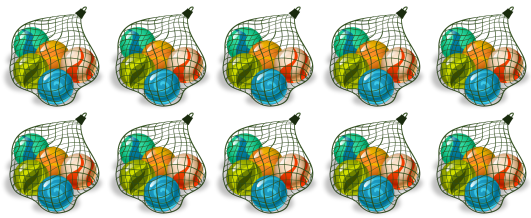

#12

How many marbles are there? Count by fives.

- 50
- 10
- 20
- 35

Show your work

TeachMe, Inc. ©2024 All rights reserved.

Question	Answer
#1	20
#2	40
#3	30
#4	choice 1
#5	choice 2
#6	15
#7	50
#8	25
#9	20
#10	choice 2
#11	choice 1
#12	choice 1

TeachMe, Inc. ©2024 All rights reserved.