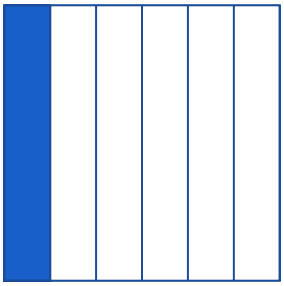

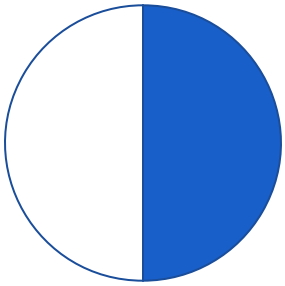

#1

Which figure shows halves?

Show your work

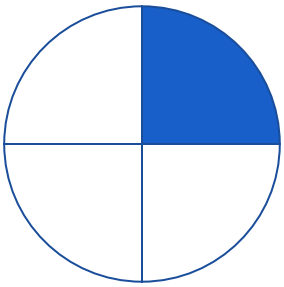

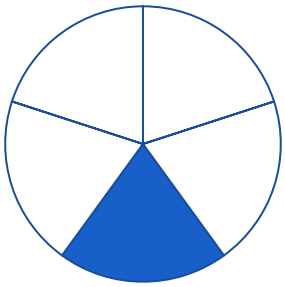

#2

Which figure shows fourths?

Show your work

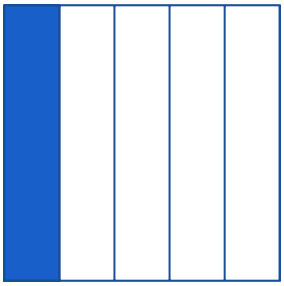

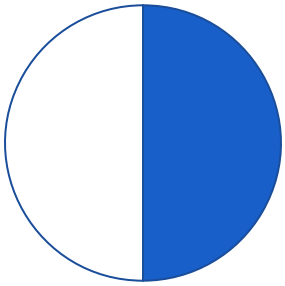

#3

Which figure shows halves?

Show your work

TeachMe, Inc. ©2023 All rights reserved.

#4

Which figure shows fourths?

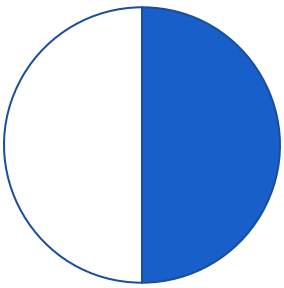

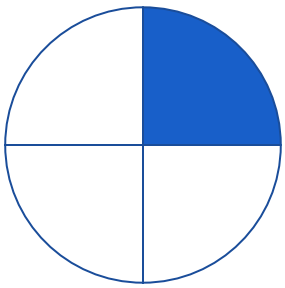

Show your work

#5

Which figure shows thirds?

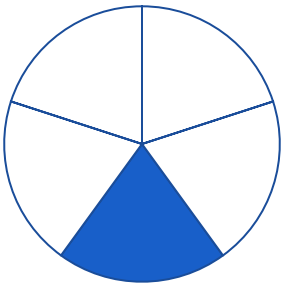

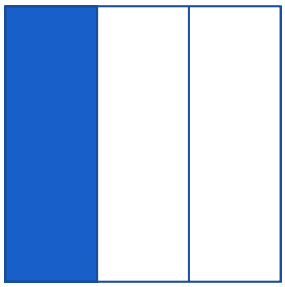

Show your work

#6

Which figure shows fourths?

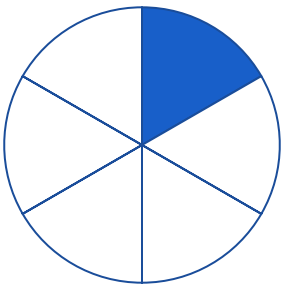

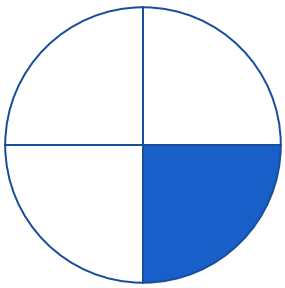

Show your work

TeachMe, Inc. ©2023 All rights reserved.

#7

Which figure shows halves?

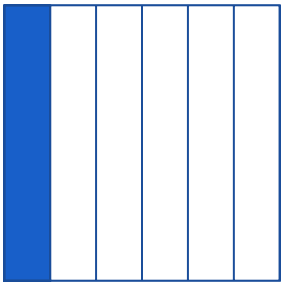

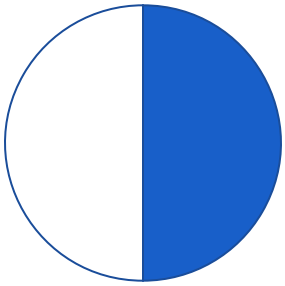

Show your work

#8

Which figure shows fourths?

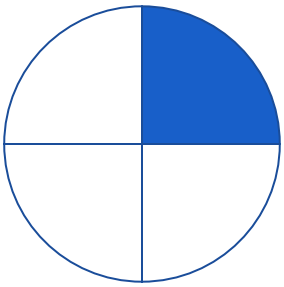

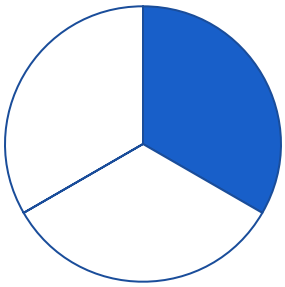

Show your work

#9

Which figure shows fourths?

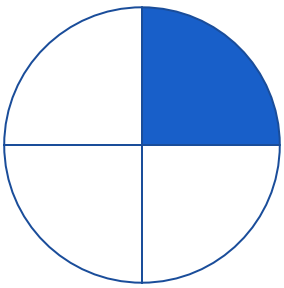

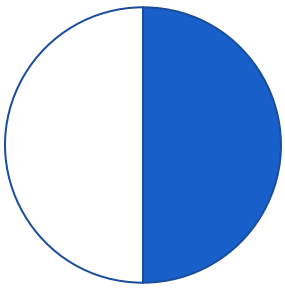

Show your work

TeachMe, Inc. ©2023 All rights reserved.

#10

Which figure shows thirds?

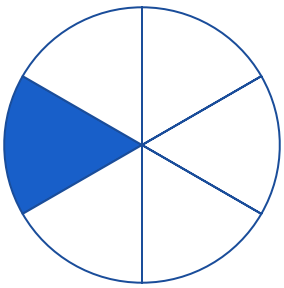

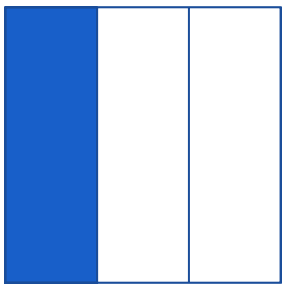

Show your work

#11

Which figure shows thirds?

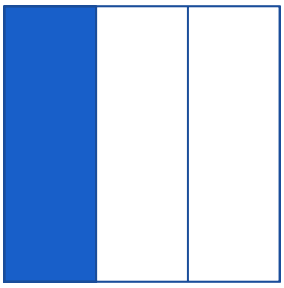

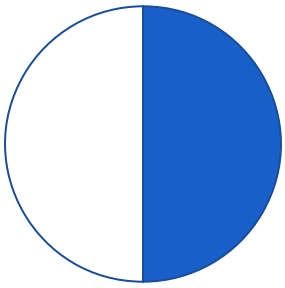

Show your work

#12

Which figure shows fourths?

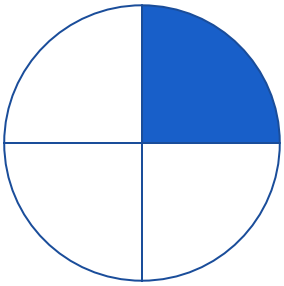

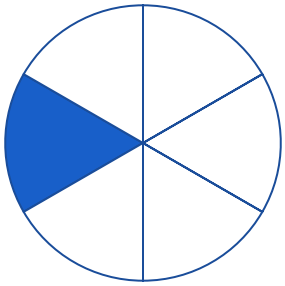

Show your work

TeachMe, Inc. ©2023 All rights reserved.

Question	Answer
#1	choice 2
#2	choice 1
#3	choice 2
#4	choice 2
#5	choice 2
#6	choice 2
#7	choice 2
#8	choice 1
#9	choice 1
#10	choice 2
#11	choice 1
#12	choice 1

Math Games
TeachMe, Inc. ©2023 All rights reserved.