#1

What is $20 + 4$?

420 16 24 204

Show your work

#2

What is $30 + 6$?

Show your work

#3

What is $30 + 8$?

22 830 38 308

Show your work


TeachMe, Inc. ©2024 All rights reserved.

#4

What is $30 + 1$?

29 130 31 301

Show your work

#5

What is $30 + 7$?

Show your work

#6

What is $30 + 7$?

307 730 37 23

Show your work


TeachMe, Inc. ©2024 All rights reserved.

#7

What is $20 + 2$?

Show your work

#8

What is $20 + 8$?

28 208 12 820

Show your work

#9

What is $20 + 5$?

205 25 520 15

Show your work


TeachMe, Inc. ©2024 All rights reserved.

#10

What is $20 + 2$?

Show your work

#11

What is $10 + 8$?

Show your work

#12

What is $10 + 1$?

9 110 11 101

Show your work


TeachMe, Inc. ©2024 All rights reserved.

| Question | Answer |
|---|---|
| #1 | choice 3 |
| #2 | 36 |
| #3 | choice 3 |
| #4 | choice 3 |
| #5 | 37 |
| #6 | choice 3 |
| #7 | 22 |
| #8 | choice 1 |
| #9 | choice 2 |
| #10 | 22 |
| #11 | 18 |
| #12 | choice 3 |

Math Games
TeachMe, Inc. ©2024 All rights reserved.