#1

Estimate the product. Round the first factor to the nearest 10, and then multiply:

$$12 \times 9$$

Show your work

#2

Estimate the product. Round the first factor to the nearest 10, and then multiply:

$$29 \times 2$$

Show your work

#3

Estimate the product. Round the first factor to the nearest 10, and then multiply:

$$11 \times 9$$

- 90
- 70
- 80
- 100

Show your work

TeachMe, Inc. ©2024 All rights reserved.

#4

Estimate the product. Round the first factor to the nearest 10, and then multiply:

$$25 \times 8$$

- 230
- 260
- 210
- 240

Show your work

#5

Estimate the product. Round the first factor to the nearest 10, and then multiply:

$$17 \times 3$$

- 90
- 80
- 30
- 60

Show your work

#6

Estimate the product. Round the first factor to the nearest 10, and then multiply:

$$12 \times 10$$

Show your work

TeachMe, Inc. ©2024 All rights reserved.

#7

Estimate the product. Round the first factor to the nearest 10, and then multiply:

$$15 \times 5$$

$\square$

Show your work

#8

Estimate the product. Round the first factor to the nearest 10, and then multiply:

$$13 \times 7$$

$\square$

Show your work

#9

Estimate the product. Round the first factor to the nearest 10, and then multiply:

$$27 \times 10$$

- ○ 300
- ○ 370
- ○ 220
- ○ 330

Show your work

TeachMe, Inc. ©2024 All rights reserved.

#10

Estimate the product. Round the first factor to the nearest 10, and then multiply:

$$24 \times 4$$

- 90
- 110
- 50
- 80

Show your work

#11

Estimate the product. Round the first factor to the nearest 10, and then multiply:

$$22 \times 2$$

Show your work

#12

Estimate the product. Round the first factor to the nearest 10, and then multiply:

$$27 \times 10$$

- 300
- 370
- 220
- 330

Show your work

TeachMe, Inc. ©2024 All rights reserved.

Question	Answer
#1	90
#2	60
#3	choice 1
#4	choice 4
#5	choice 4
#6	100
#7	100
#8	70
#9	choice 1
#10	choice 4
#11	40
#12	choice 1

TeachMe, Inc. ©2024 All rights reserved.