#1

Which two numbers have a product of 8?

7 4 3 2

Show your work

#2

Which two numbers have a product of 20?

8 10 9 2

Show your work

#3

Which two numbers have a product of 16?

8 10 2 6

Show your work

TeachMe, Inc. ©2024 All rights reserved.

#4

Which two numbers have a product of 15?

5 10 3 9

Show your work

#5

Which two numbers have a product of 14?

2 4 5 7

Show your work

#6

Which two numbers have a product of 18?

8 9 2 5

Show your work

TeachMe, Inc. ©2024 All rights reserved.

#7

Which two numbers have a product of 15?

3 7 5 4

Show your work

#8

Which two numbers have a product of 20?

10 5 8 4

Show your work

#9

Which two numbers have a product of 14?

2 8 9 7

Show your work

TeachMe, Inc. ©2024 All rights reserved.

#10

Which two numbers have a product of 6?

5 3 2 7

Show your work

#11

Which two numbers have a product of 20?

5 8 10 2

Show your work

#12

Which two numbers have a product of 12?

7 4 5 3

Show your work

TeachMe, Inc. ©2024 All rights reserved.

Question	Answer
#1	choice 2, choice 4
#2	choice 2, choice 4
#3	choice 1, choice 3
#4	choice 1, choice 3
#5	choice 4, choice 1
#6	choice 3, choice 2
#7	choice 1, choice 3
#8	choice 2, choice 4
#9	choice 4, choice 1
#10	choice 2, choice 3
#11	choice 3, choice 4
#12	choice 2, choice 4

TeachMe, Inc. ©2024 All rights reserved.