#1

Which shape has 3 sides?

- Square
- Equilateral Triangle
- Pentagon

Show your work

#2

Which shape has 4 equal sides?

- Pentagon
- Equilateral Triangle
- Rhombus

Show your work

#3

Which shape has 2 acute angles, 2 obtuse angles, and 4 equal sides?

- Trapezoid
- Rhombus
- Rectangle

Show your work

TeachMe, Inc. ©2024 All rights reserved.

#4

Which shape has 3 corners?

- Square
- Pentagon
- Equilateral Triangle

Show your work

#5

Which shape has 4 equal sides?

- Rhombus
- Pentagon
- Equilateral Triangle

Show your work

#6

Which shape has 5 angles?

- Trapezoid
- Rectangle
- Pentagon

Show your work

TeachMe, Inc. ©2024 All rights reserved.

#7

Which shape has 3 sides?

Pentagon

Square

Equilateral Triangle

Show your work

#8

Which shape has 3 corners?

Pentagon

Square

Equilateral Triangle

Show your work

#9

Which shape has 4 equal sides?

Equilateral Triangle

Pentagon

Rhombus

Show your work

TeachMe, Inc. ©2024 All rights reserved.

#10

Which shape has 4 equal sides?

- Rhombus
- Pentagon
- Equilateral Triangle

Show your work

#11

Which shape has 4 right angles?

- Trapezoid
- Pentagon
- Square

Show your work

#12

Which shape has 2 acute angles, 2 obtuse angles, and 4 equal sides?

- Rectangle
- Trapezoid
- Rhombus

Show your work

TeachMe, Inc. ©2024 All rights reserved.

Question	Answer
#1	choice 2
#2	choice 3
#3	choice 2
#4	choice 3
#5	choice 1
#6	choice 3
#7	choice 3
#8	choice 3
#9	choice 3
#10	choice 1
#11	choice 3
#12	choice 3

TeachMe, Inc. ©2024 All rights reserved.