#1

How much money does Dylan need to buy 3 apples and 4 crayons?

Item	Price
plate	$4.10
basketball	$2.50
crayon	$2.00
apple	$2.50
cupcake	$3.60

$

Show your work

#2

How much money does Luke need to buy 1 basketball and 2 pies?

Item	Price
plate	$1.30
pen	$4.60
cupcake	$4.40
pie	$3.30
basketball	$1.90
apple	$2.80

- $7.00
- $8.00
- $8.50
- $6.10

Show your work

#3

How much money does Jackson need to buy 2 crayons and 1 fish?

Item	Price
cupcake	$1.90
plate	$2.60
ball	$2.80
crayon	$1.80
fish	$3.10

$

Show your work

TeachMe, Inc. ©2024 All rights reserved.

#4

How much money does Kaitlyn need to buy 5 basketballs and 3 plates?

Item	Price
basketball	$3.00
rose	$4.60
plate	$4.60
apple	$1.80
pen	$2.00
crayon	$1.50

$

Show your work

#5

How much money does Kayla need to buy 3 plates and 3 basketballs?

Item	Price
fish	$4.60
basketball	$4.80
ball	$1.50
rose	$2.40
apple	$3.90
plate	$2.00
crayon	$4.50
pen	$4.90

- $26.30
- $15.90
- $20.40
- $20.10

Show your work

#6

How much money does Emma need to buy 2 fish and 3 apples?

Item	Price
cupcake	$4.90
apple	$4.30
crayon	$3.60
fish	$2.80
pie	$1.70

$

Show your work

TeachMe, Inc. ©2024 All rights reserved.

#7

How much money does Zachary need to buy 4 fish and 3 pies?

Item	Price
plate	$2.10
pen	$1.40
cupcake	$1.80
pie	$4.00
fish	$4.30
ball	$2.80

$

Show your work

#8

How much money does Julia need to buy 4 balls and 1 pen?

Item	Price
fish	$1.60
ball	$2.30
pen	$1.20
rose	$4.60
crayon	$4.90

- $13.47
- $7.56
- $9.80
- $10.40

Show your work

#9

How much money does Emily need to buy 3 apples and 1 rose?

Item	Price
basketball	$4.60
ball	$4.30
plate	$2.20
apple	$4.30
rose	$3.80
pen	$3.40
fish	$1.90

- $13.00
- $15.70
- $17.00
- $16.70

Show your work

TeachMe, Inc. ©2024 All rights reserved.

#10

How much money does Austin need to buy 2 cupcakes and 5 apples?

Item	Price
pen	$3.10
rose	$2.50
basketball	$4.20
cupcake	$3.40
apple	$3.50
pie	$1.20

$

Show your work

#11

How much money does Christopher need to buy 3 balls and 1 rose?

Item	Price
rose	$4.50
cupcake	$4.60
basketball	$3.40
crayon	$2.50
ball	$1.60

$

Show your work

#12

How much money does Michael need to buy 5 apples and 1 pen?

Item	Price
apple	$4.00
cupcake	$3.30
fish	$4.80
pie	$1.00
plate	$2.40
pen	$3.40

$

Show your work

TeachMe, Inc. ©2024 All rights reserved.

Question	Answer
#1	15.50
#2	choice 3
#3	6.70
#4	28.80
#5	choice 3
#6	18.50
#7	29.20
#8	choice 4
#9	choice 4
#10	24.30
#11	9.30
#12	23.40

TeachMe, Inc. ©2024 All rights reserved.