#1

Which of the following numbers are multiples of 3?

18 12 10 29

Show your work

#2

Which of the following numbers are multiples of 2?

29 20 30 25

Show your work

#3

Which of the following numbers are multiples of 3?

18 26 12 25

Show your work

TeachMe, Inc. ©2024 All rights reserved.

#4

Which of the following numbers are multiples of 3?

25 30 12 18

Show your work

#5

Which of the following numbers are multiples of 2?

13 21 8 22

Show your work

#6

Which of the following numbers are multiples of 3?

28 17 6 29

Show your work

TeachMe, Inc. ©2024 All rights reserved.

#7

Which of the following numbers are multiples of 3?

13 30 10 15

Show your work

#8

Which of the following numbers are multiples of 3?

24 27 19 17

Show your work

#9

Which of the following numbers are multiples of 3?

28 24 27 16

Show your work

TeachMe, Inc. ©2024 All rights reserved.

#10

Which of the following numbers are multiples of 2?

22 17 14 10

Show your work

#11

Which of the following numbers are multiples of 3?

18 30 17 15

Show your work

#12

Which of the following numbers are multiples of 2?

30 14 17 18

Show your work

TeachMe, Inc. ©2024 All rights reserved.

Question	Answer
#1	choice 2, choice 1
#2	choice 2, choice 3
#3	choice 1, choice 3
#4	choice 2, choice 3, choice 4
#5	choice 3, choice 4
#6	choice 3
#7	choice 2, choice 4
#8	choice 2, choice 1
#9	choice 3, choice 2
#10	choice 4, choice 1, choice 3
#11	choice 1, choice 2, choice 4
#12	choice 4, choice 1, choice 2

Math Games
TeachMe, Inc. ©2024 All rights reserved.