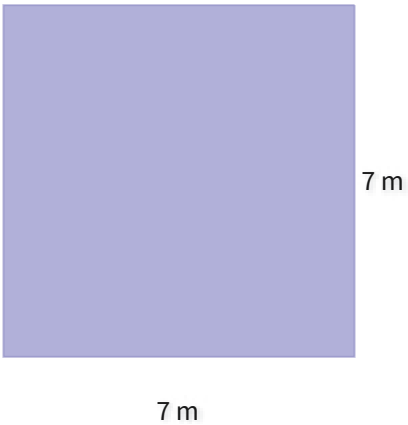

#1

What is the area of this figure?

$\square$ m^2

Show your work

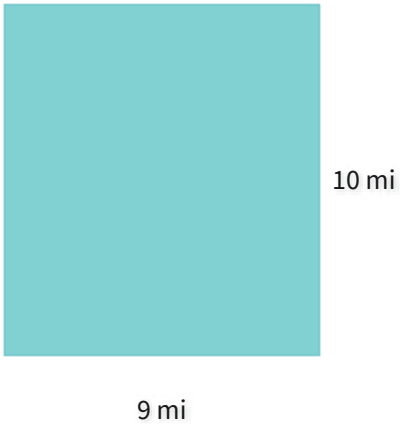

#2

What is the area of this figure?

$\square$ mi^2

Show your work

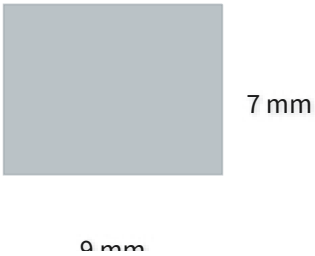

#3

What is the area of this figure?

- ○ $51\ mm^2$
- ○ $47\ mm^2$
- ○ $63\ mm^2$
- ○ $49\ mm^2$

Show your work

TeachMe, Inc. ©2024 All rights reserved.

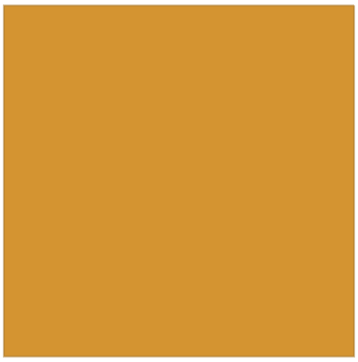

#4

What is the area of this figure?

$\square$ mi^2

Show your work

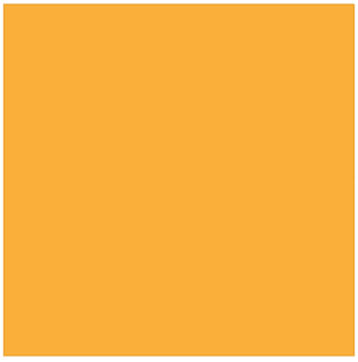

#5

What is the area of this figure?

$\square$ ft^2

Show your work

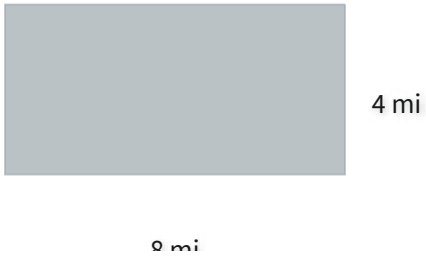

#6

What is the area of this figure?

- ○ $30\ mi^2$
- ○ $32\ mi^2$
- ○ $39\ mi^2$
- ○ $25\ mi^2$

Show your work

TeachMe, Inc. ©2024 All rights reserved.

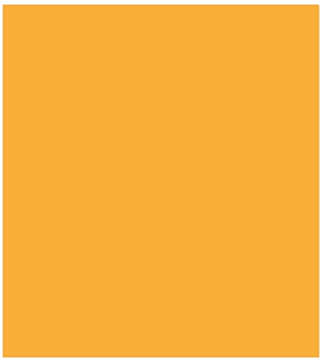

#7

What is the area of this figure?

$\square$ in^2

Show your work

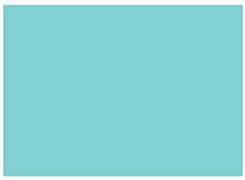

#8

What is the area of this figure?

- ○ $46\ ft^2$
- ○ $32\ ft^2$
- ○ $30\ ft^2$
- ○ $35\ ft^2$

Show your work

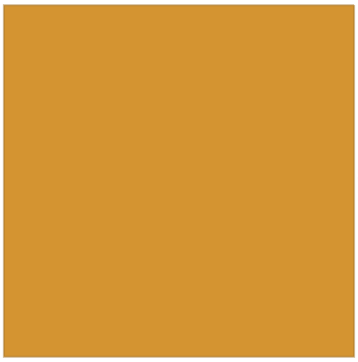

#9

What is the area of this figure?

$\square$ in^2

Show your work

TeachMe, Inc. ©2024 All rights reserved.

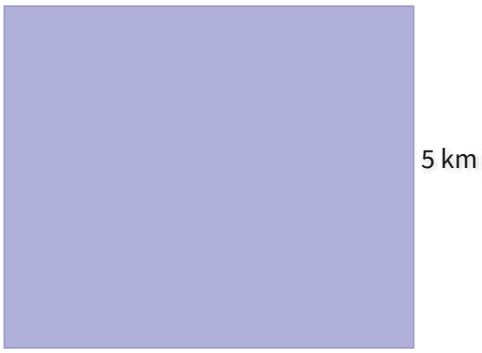

#10

What is the area of this figure?

$\square$ km^2

Show your work

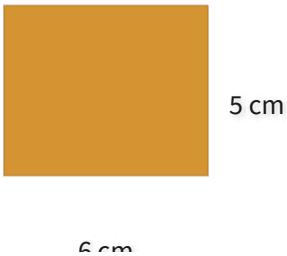

#11

What is the area of this figure?

- ○ $26\ cm^2$
- ○ $36\ cm^2$
- ○ $30\ cm^2$
- ○ $29\ cm^2$

Show your work

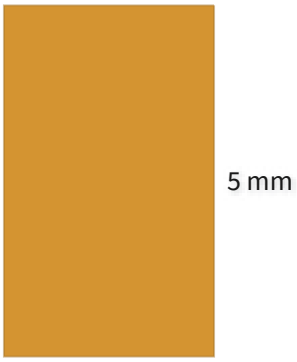

#12

What is the area of this figure?

$\square$ mm^2

Show your work

TeachMe, Inc. ©2024 All rights reserved.

Question	Answer
#1	49
#2	90
#3	choice 3
#4	49
#5	9
#6	choice 2
#7	90
#8	choice 4
#9	36
#10	30
#11	choice 3
#12	15

TeachMe, Inc. ©2024 All rights reserved.