#1

Which figure has a greater perimeter?

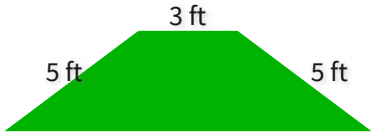

11 ft

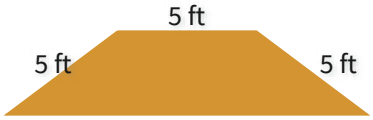

13 ft

Show your work

#2

Which figure has a greater perimeter?

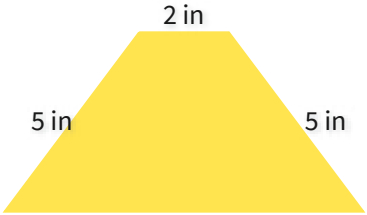

8 in

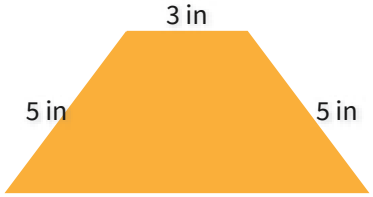

9 in

Show your work

#3

Which figure has a greater perimeter?

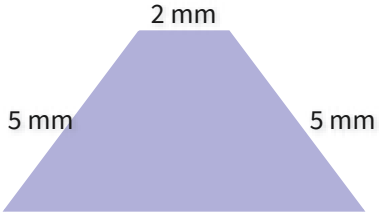

8 mm

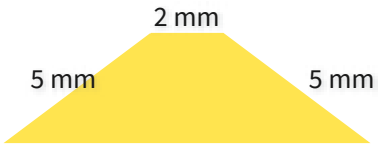

10 mm

Show your work

TeachMe, Inc. ©2024 All rights reserved.

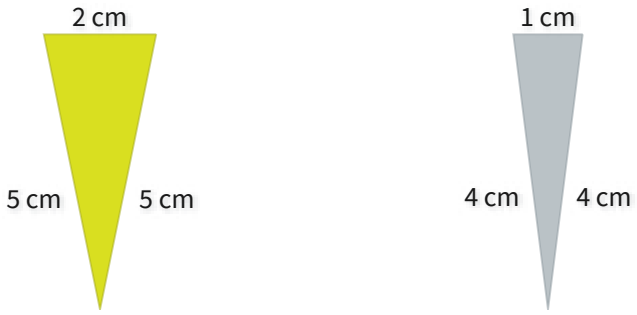

#4

Which figure has a greater perimeter?

Show your work

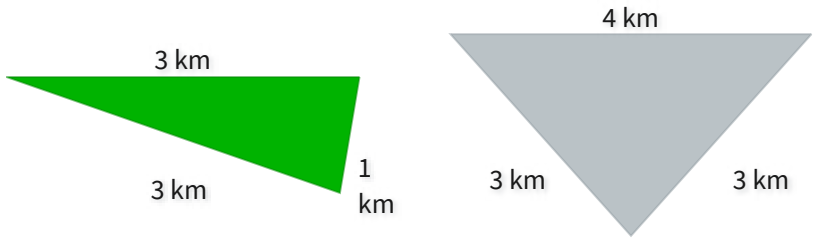

#5

Which figure has a greater perimeter?

Show your work

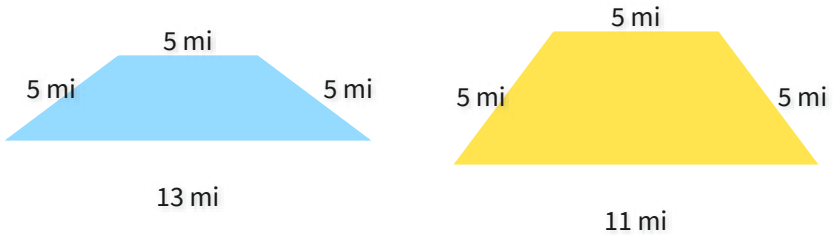

#6

Which figure has a greater perimeter?

Show your work

TeachMe, Inc. ©2024 All rights reserved.

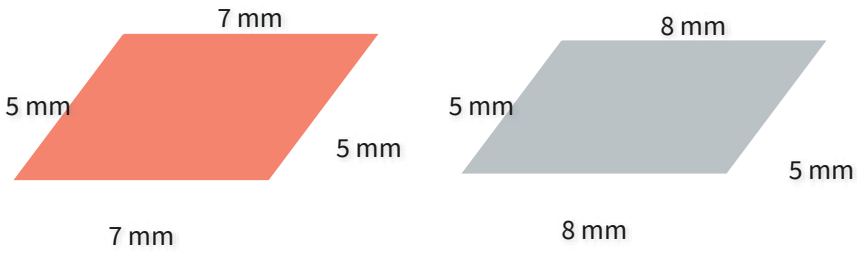

#7

Which figure has a greater perimeter?

Show your work

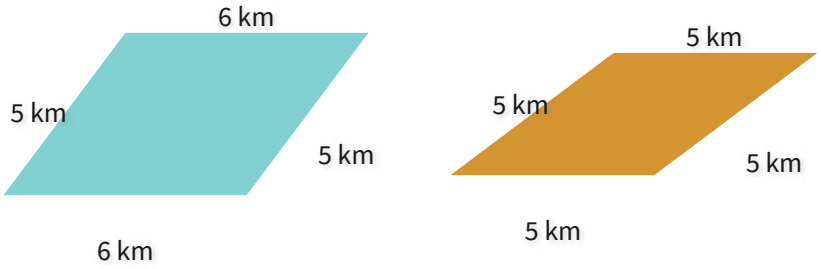

#8

Which figure has a greater perimeter?

Show your work

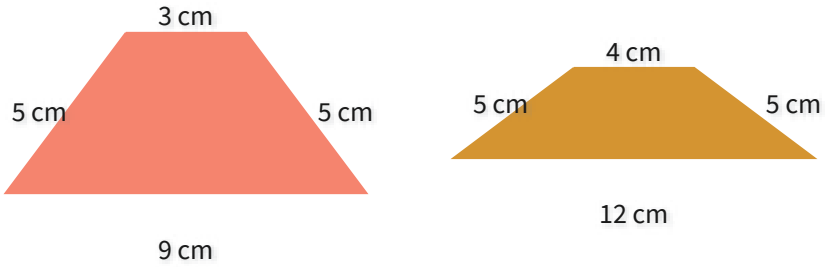

#9

Which figure has a greater perimeter?

Show your work

TeachMe, Inc. ©2024 All rights reserved.

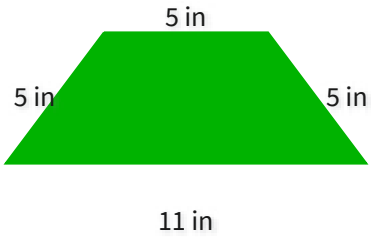

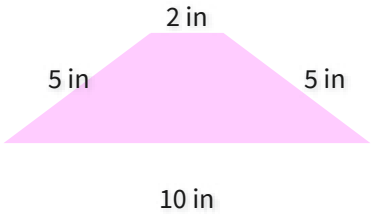

#10

Which figure has a greater perimeter?

Show your work

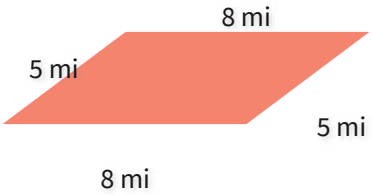

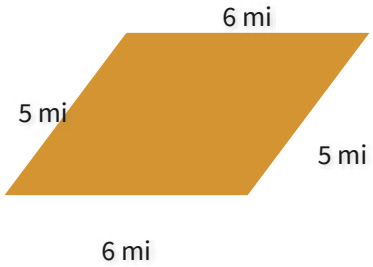

#11

Which figure has a greater perimeter?

Show your work

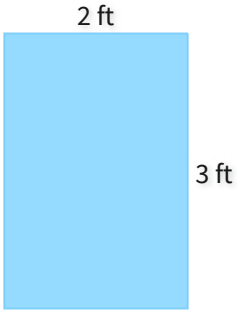

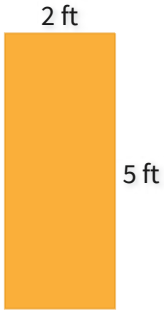

#12

Which figure has a greater area?

Show your work

TeachMe, Inc. ©2024 All rights reserved.

Question	Answer
#1	choice 2
#2	choice 2
#3	choice 2
#4	choice 1
#5	choice 2
#6	choice 1
#7	choice 2
#8	choice 1
#9	choice 2
#10	choice 1
#11	choice 1
#12	choice 2

TeachMe, Inc. ©2024 All rights reserved.