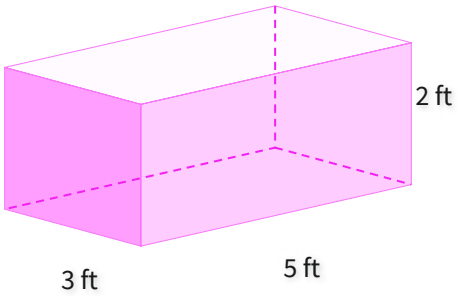

#1

What is the volume?

cubic ft

Show your work

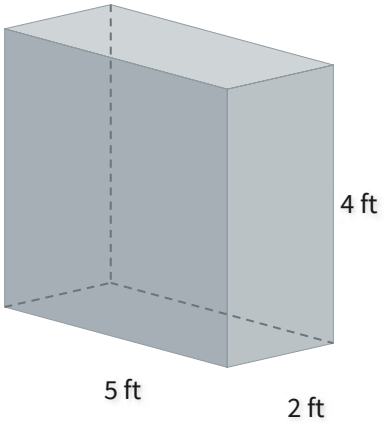

#2

What is the volume?

cubic ft

Show your work

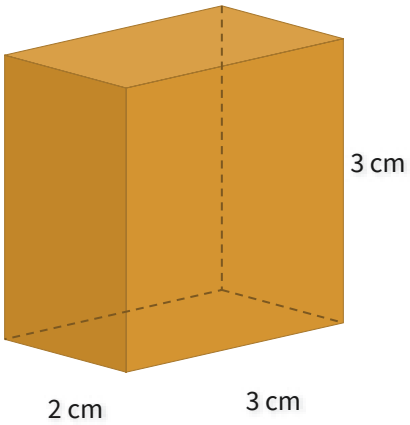

#3

What is the volume?

cubic cm

Show your work

TeachMe, Inc. ©2024 All rights reserved.

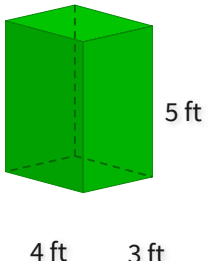

#4

What is the volume?

- 68 cubic ft
- 74 cubic ft
- 78 cubic ft
- 60 cubic ft

Show your work

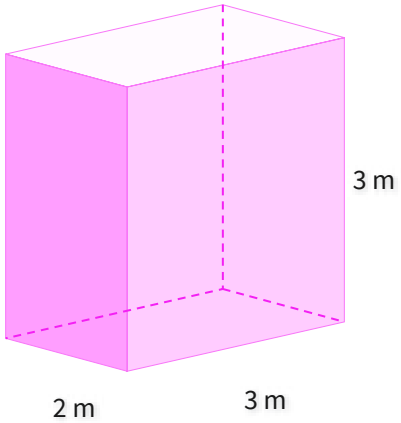

#5

What is the volume?

☐ cubic m

Show your work

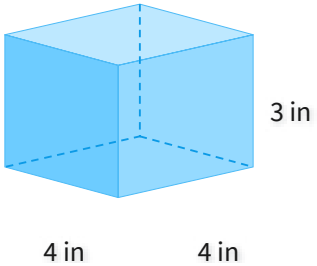

#6

What is the volume?

- 57 cubic in
- 43 cubic in
- 48 cubic in
- 59 cubic in

Show your work

TeachMe, Inc. ©2024 All rights reserved.

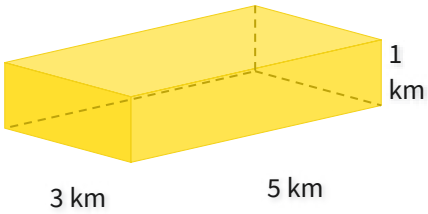

#7

What is the volume?

cubic km

Show your work

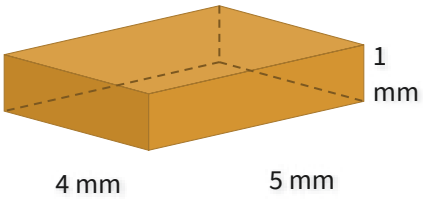

#8

What is the volume?

cubic mm

Show your work

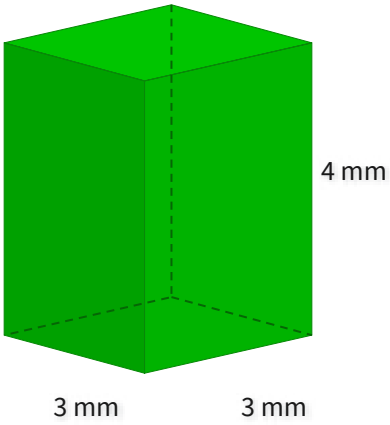

#9

What is the volume?

cubic mm

Show your work

TeachMe, Inc. ©2024 All rights reserved.

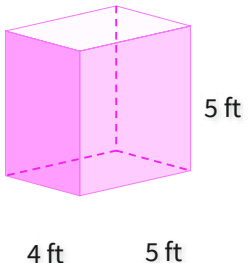

#10

What is the volume?

- 100 cubic ft
- 70 cubic ft
- 123 cubic ft
- 130 cubic ft

Show your work

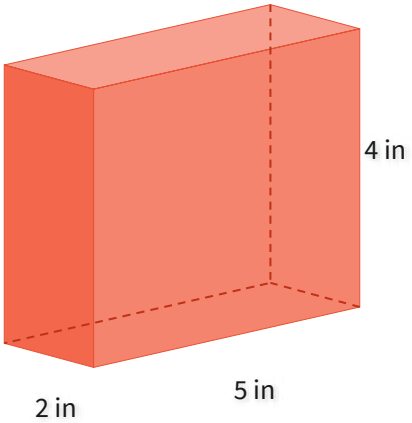

#11

What is the volume?

☐ cubic in

Show your work

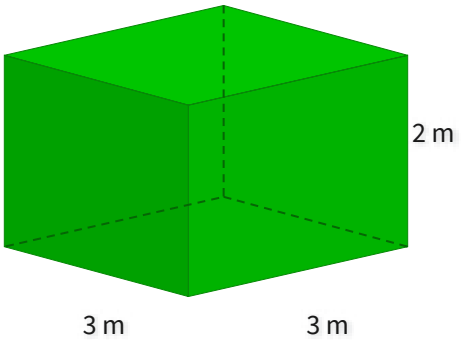

#12

What is the volume?

☐ cubic m

Show your work

TeachMe, Inc. ©2024 All rights reserved.

Question	Answer
#1	30
#2	40
#3	18
#4	choice 4
#5	18
#6	choice 3
#7	15
#8	20
#9	36
#10	choice 1
#11	40
#12	18

TeachMe, Inc. ©2024 All rights reserved.