Name:

#1

What is the mode?

6,5,9,10,9,9

- 7
- 10
- 9
- 12

Show your work

#2

What is the mode?

1,8,8,7,2,8

Show your work

#3

What is the mode?

10,8,8,5,7,8

Show your work



TeachMe, Inc. ©2024 All rights reserved.

#4

What is the mode?

9,1,7,3,7,7

- 4
- 10
- 6
- 7

Show your work

#5

What is the mode?

9,10,5,3,5,5

Show your work

#6

What is the mode?

9,8,9,6,3,9

- 10
- 6
- 9
- 12

Show your work



TeachMe, Inc. ©2024 All rights reserved.

#7

What is the mode?

10,6,7,6,8,6

- 9
- 8
- 5
- 6

Show your work

#8

What is the mode?

1,8,2,7,2,2

Show your work

#9

What is the mode?

10,3,7,2,7,7

Show your work


TeachMe, Inc. ©2024 All rights reserved.

#10

What is the mode?

10,9,5,8,5,5

- 8
- 4
- 5
- 7

Show your work

#11

What is the mode?

1,7,8,7,5,7

- 10
- 9
- 8
- 7

Show your work

#12

What is the mode?

3,2,6,8,3,3

Show your work


TeachMe, Inc. ©2024 All rights reserved.

| Question | Answer |
|---|---|
| #1 | 9 |
| #2 | 8 |
| #3 | 8 |
| #4 | 7 |
| #5 | 5 |
| #6 | 9 |
| #7 | 6 |
| #8 | 2 |
| #9 | 7 |
| #10 | 5 |
| #11 | 7 |
| #12 | 3 |

TeachMe, Inc. ©2024 All rights reserved.