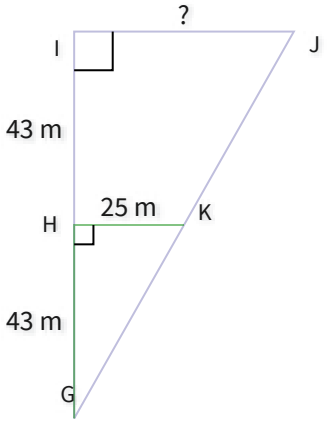

#1

## What is the missing length?

m

Show your work

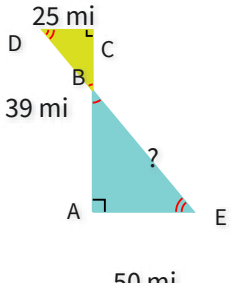

#2

## What is the missing length?

- 78 mi
- 87 mi
- 100 mi
- 67 mi

Show your work

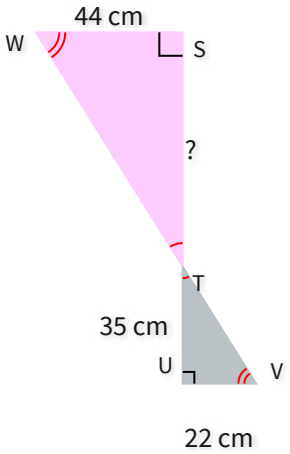

#3

## What is the missing length?

cm

Show your work


TeachMe, Inc. ©2025 All rights reserved.

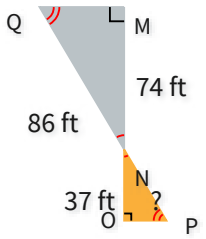

#4

## What is the missing length?

- 43 ft
- 36 ft
- 32 ft
- 40 ft

Show your work

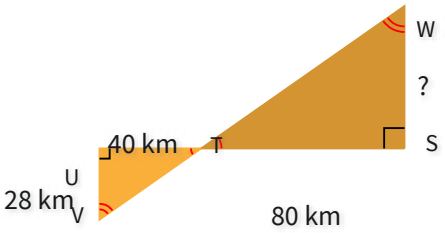

#5

## What is the missing length?

- 67 km
- 70 km
- 56 km
- 41 km

Show your work

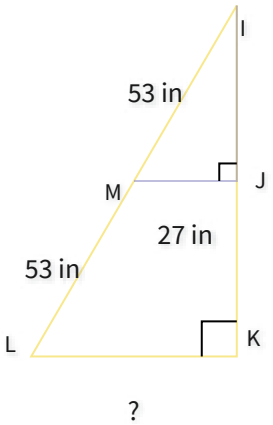

#6

## What is the missing length?

☐ in

Show your work


TeachMe, Inc. ©2025 All rights reserved.

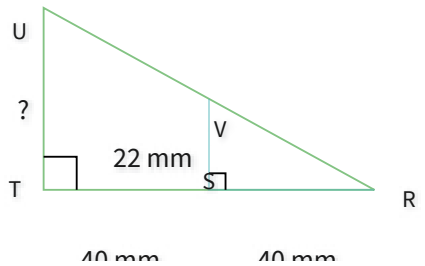

#7

## What is the missing length?

- 42 mm
- 49 mm
- 47 mm
- 44 mm

Show your work

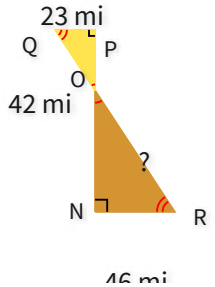

#8

## What is the missing length?

- 79 mi
- 93 mi
- 84 mi
- 101 mi

Show your work

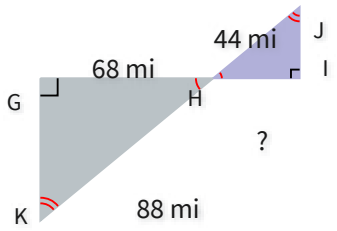

#9

## What is the missing length?

- 34 mi
- 32 mi
- 39 mi
- 31 mi

Show your work


TeachMe, Inc. ©2025 All rights reserved.

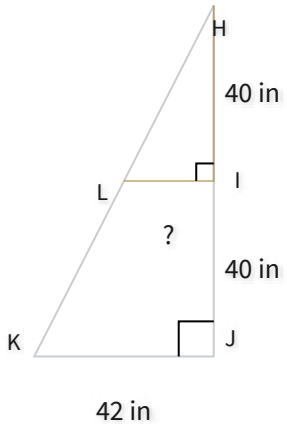

#10

## What is the missing length?

in

Show your work

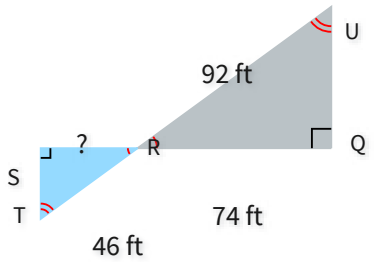

#11

## What is the missing length?

- 32 ft
- 29 ft
- 31 ft
- 37 ft

Show your work

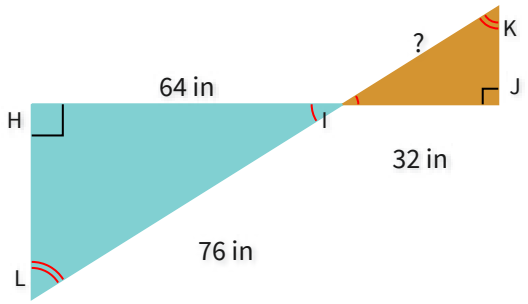

#12

## What is the missing length?

in

Show your work


TeachMe, Inc. ©2025 All rights reserved.

| Question | Answer |
|---|---|
| #1 | 50 |
| #2 | choice 1 |
| #3 | 70 |
| #4 | choice 1 |
| #5 | choice 3 |
| #6 | 54 |
| #7 | choice 4 |
| #8 | choice 3 |
| #9 | choice 1 |
| #10 | 21 |
| #11 | choice 4 |
| #12 | 38 |

TeachMe, Inc. ©2025 All rights reserved.