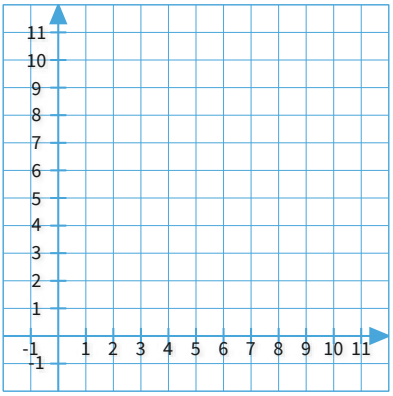

Graph the line that has a slope of 1 and includes the point (1,0). Click to select points on the graph.

#1

Show your work

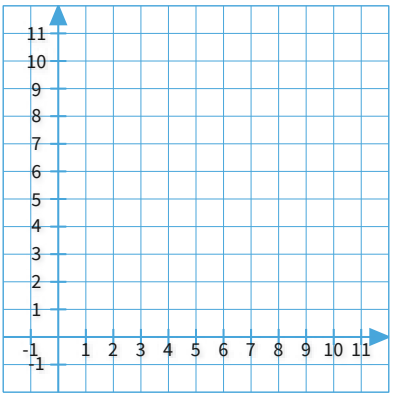

Graph the line that has a slope of $-\frac{2}{3}$ and includes the point (2,3). Click to select points on the graph.

#2

Show your work

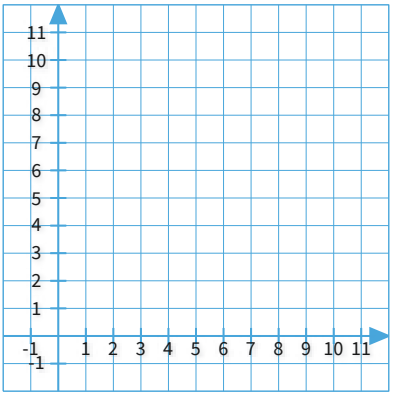

Graph the line that has a slope of -2 and includes the point (3,8). Click to select points on the graph.

#3

Show your work

TeachMe, Inc. ©2025 All rights reserved.

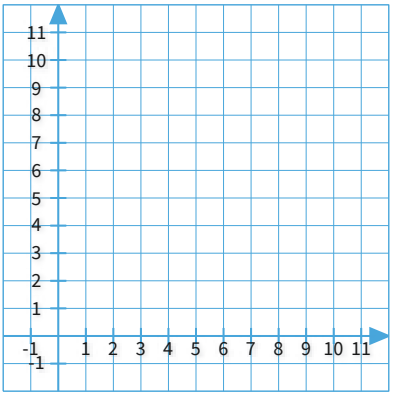

Graph the line that has a slope of $2\frac{1}{2}$ and includes the point (4,8). Click to select points on the graph.

#4

Show your work

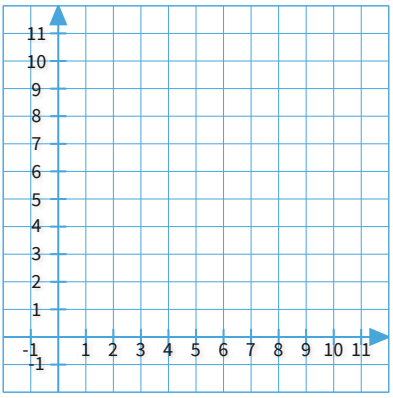

Graph the line that has a slope of $3\frac{1}{3}$ and includes the point (6,10). Click to select points on the graph.

#5

Show your work

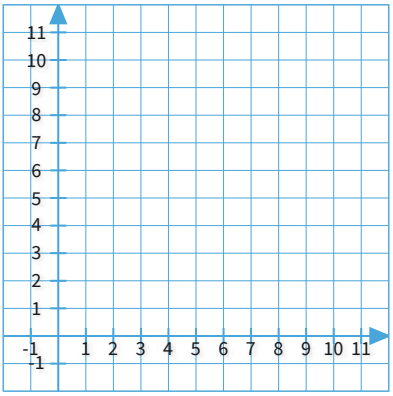

Graph the line that has a slope of $-2\frac{2}{3}$ and includes the point (0,8). Click to select points on the graph.

#6

Show your work

TeachMe, Inc. ©2025 All rights reserved.

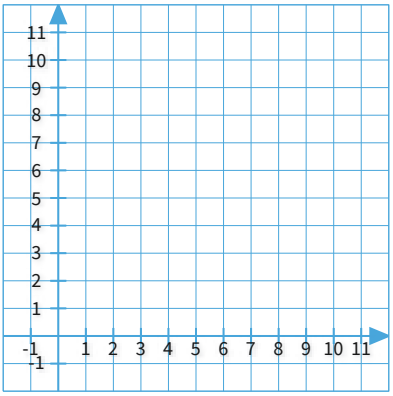

Graph the line that has a slope of $\frac{2}{3}$ and includes the point (1,3). Click to select points on the graph.

#7

Show your work

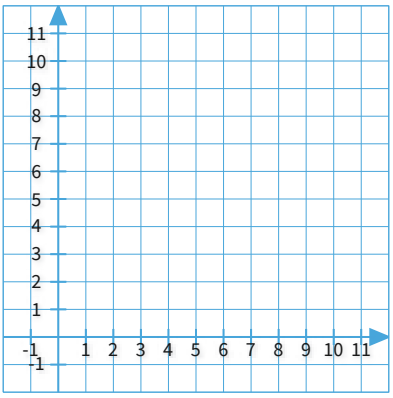

Graph the line that has a slope of $-\frac{2}{3}$ and includes the point (0,5). Click to select points on the graph.

#8

Show your work

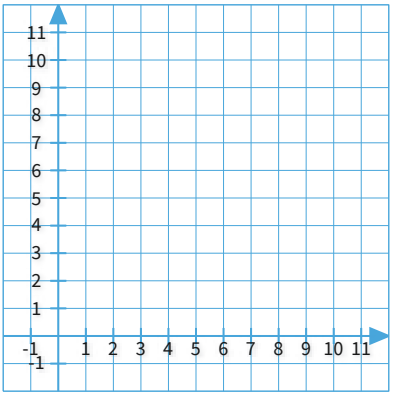

Graph the line that has a slope of 3 and includes the point (3,3). Click to select points on the graph.

#9

Show your work

TeachMe, Inc. ©2025 All rights reserved.

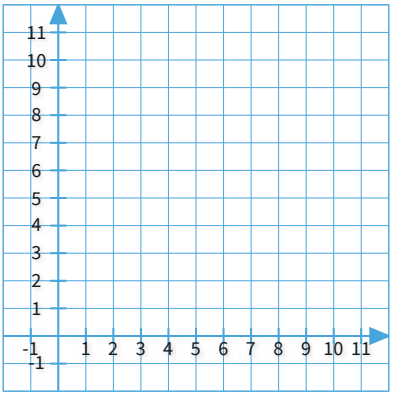

Graph the line that has a slope of $1\frac{1}{2}$ and includes the point (9,7). Click to select points on the graph.

#10

Show your work

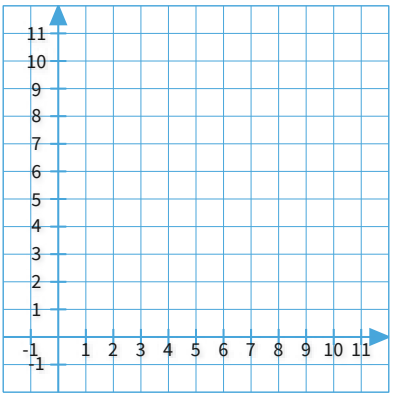

Graph the line that has a slope of $-\frac{1}{4}$ and includes the point (10,2). Click to select points on the graph.

#11

Show your work

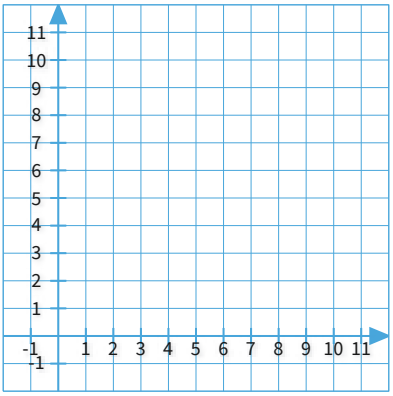

Graph the line that has a slope of $\frac{1}{3}$ and includes the point (9,2). Click to select points on the graph.

#12

Show your work

TeachMe, Inc. ©2025 All rights reserved.

Question	Answer
#1	[object Object]
#2	[object Object]
#3	[object Object]
#4	[object Object]
#5	[object Object]
#6	[object Object]
#7	[object Object]
#8	[object Object]
#9	[object Object]
#10	[object Object]
#11	[object Object]
#12	[object Object]

TeachMe, Inc. ©2025 All rights reserved.