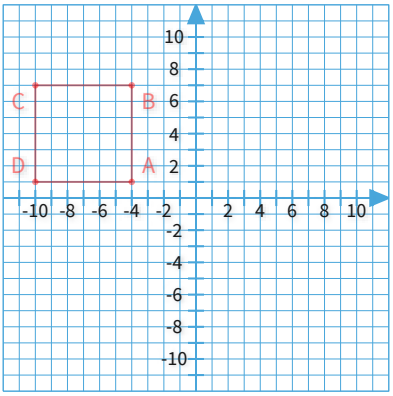

Graph the image of rectangle ABCD after a translation 3 units down.

#1

Show your work

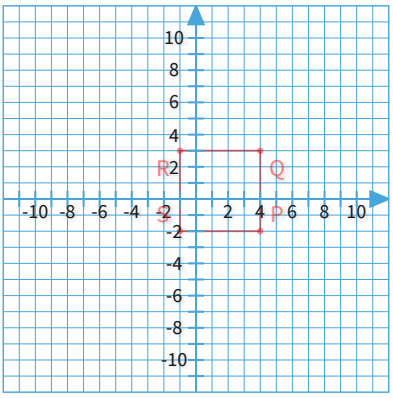

Graph the image of rectangle PQRS after a translation 6 units up.

#2

Show your work

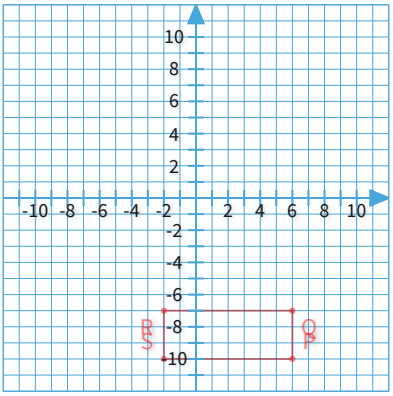

Graph the image of rectangle PQRS after a translation 4 units up.

#3

Show your work


TeachMe, Inc. ©2024 All rights reserved.

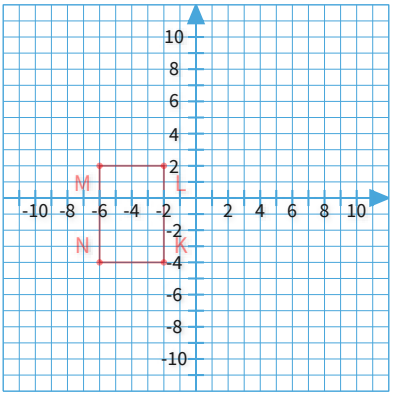

Graph the image of rectangle KLMN after a translation 4 units up.

#4

Show your work

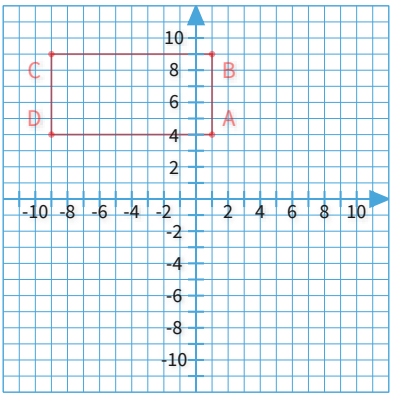

Graph the image of rectangle ABCD after a translation 3 units down.

#5

Show your work

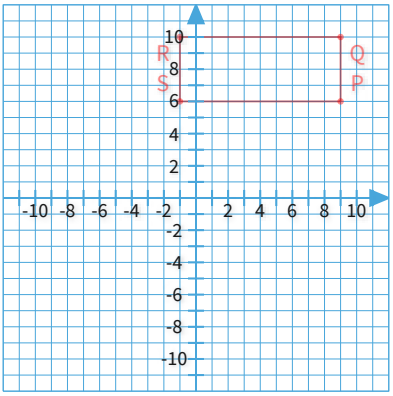

Graph the image of rectangle PQRS after a translation 15 units down.

#6

Show your work


TeachMe, Inc. ©2024 All rights reserved.

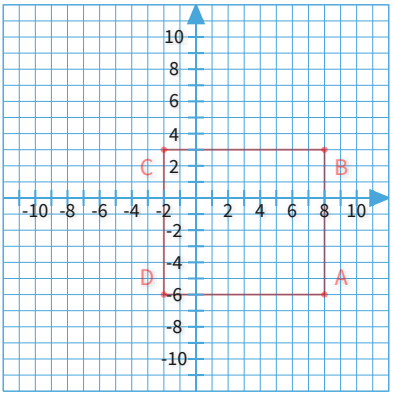

Graph the image of rectangle ABCD after a translation 5 units up.

#7

Show your work

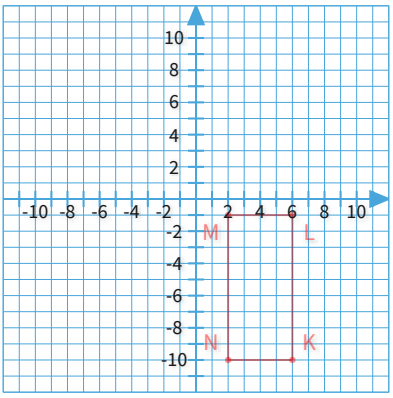

Graph the image of rectangle KLMN after a translation 11 units up.

#8

Show your work

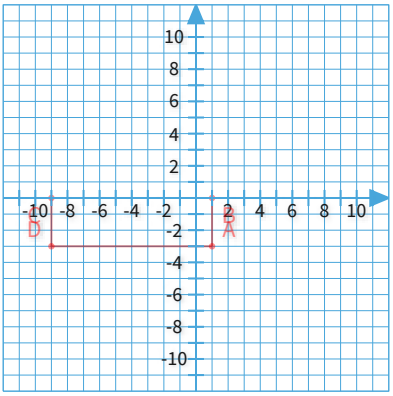

Graph the image of rectangle ABCD after a translation 3 units up.

#9

Show your work


TeachMe, Inc. ©2024 All rights reserved.

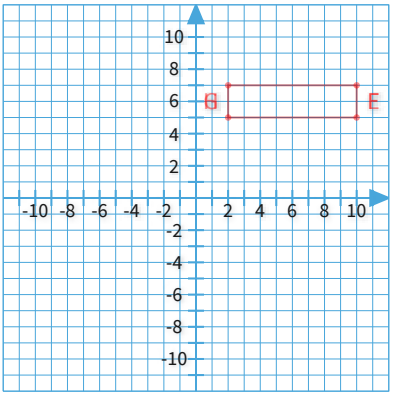

Graph the image of rectangle EFGH after a translation 4 units down.

#10

Show your work

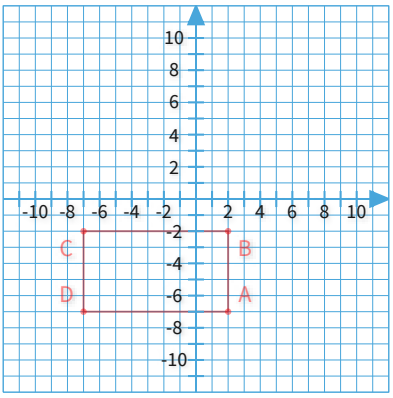

Graph the image of rectangle ABCD after a translation 6 units up.

#11

Show your work

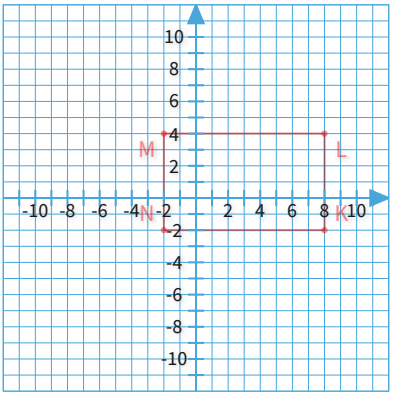

Graph the image of rectangle KLMN after a translation 4 units up.

#12

Show your work


TeachMe, Inc. ©2024 All rights reserved.

| Question | Answer |
|---|---|
| #1 | -10,-2,-4,-2,-4,4,-10,4 |
| #2 | -1,4,4,4,4,9,-1,9 |
| #3 | -2,-6,6,-6,6,-3,-2,-3 |
| #4 | -6,0,-2,0,-2,6,-6,6 |
| #5 | -9,1,1,1,1,6,-9,6 |
| #6 | -1,-9,9,-9,9,-5,-1,-5 |
| #7 | -2,-1,8,-1,8,8,-2,8 |
| #8 | 2,1,6,1,6,10,2,10 |
| #9 | -9,0,1,0,1,3,-9,3 |
| #10 | 2,1,10,1,10,3,2,3 |
| #11 | -7,-1,2,-1,2,4,-7,4 |
| #12 | -2,2,8,2,8,8,-2,8 |


TeachMe, Inc. ©2024 All rights reserved.