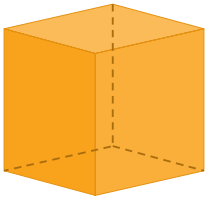

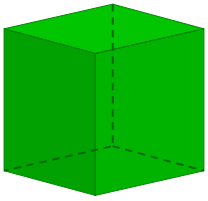

#1

The figures below are similar. What is h?

20 cm

h

- 12 centimeters
- 8 centimeters
- 9 centimeters
- 7 centimeters

Show your work

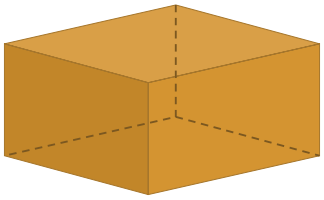

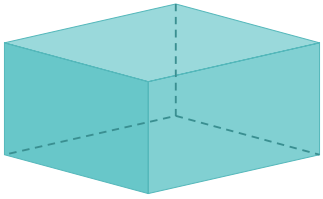

#2

The figures below are similar. What is t?

2 in

t

- 11 inches
- 12 inches
- 10 inches
- 8 inches

Show your work

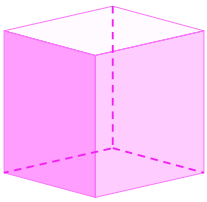

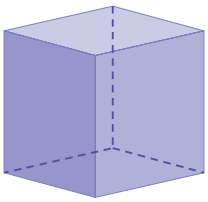

#3

The figures below are similar. What is j?

9 mi

i

- 2 miles
- 6 miles
- 3 miles
- 4 miles

Show your work

TeachMe, Inc. ©2024 All rights reserved.

#4

The figures below are similar. What is e?

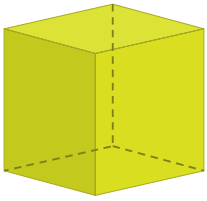

e

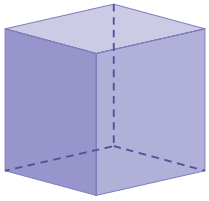

19 mi

- 3 miles
- 1 miles
- 4 miles
- 2 miles

Show your work

#5

The figures below are similar. What is f?

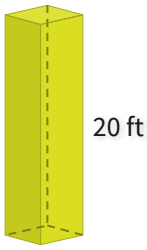

f

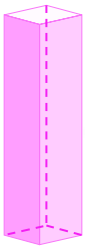

1 ft

feet

Show your work

#6

The figures below are similar. What is e?

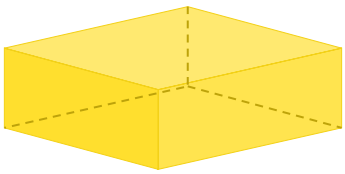

e

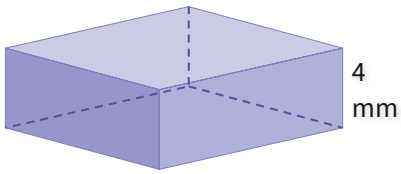

12 mm

millimeters

Show your work

TeachMe, Inc. ©2024 All rights reserved.

#7

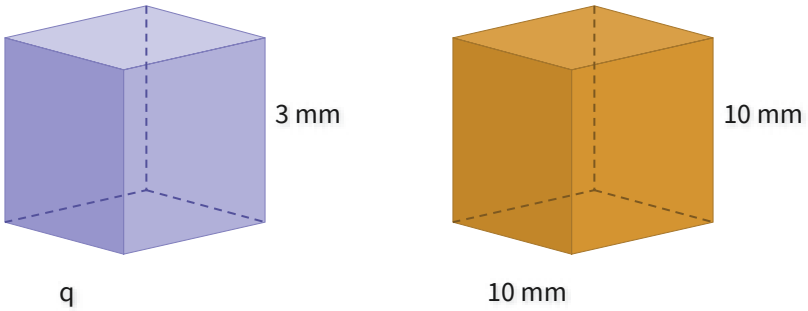

The figures below are similar. What is q?

millimeters

Show your work

#8

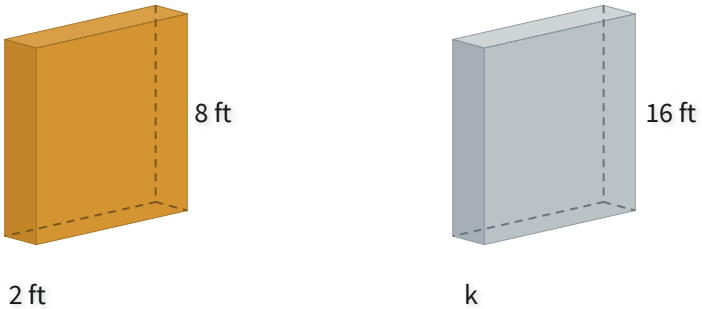

The figures below are similar. What is k?

feet

Show your work

#9

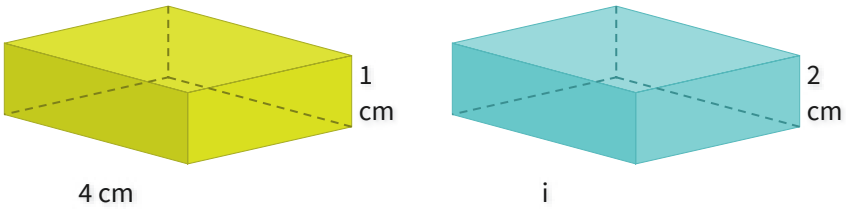

The figures below are similar. What is i?

centimeters

Show your work

TeachMe, Inc. ©2024 All rights reserved.

#10

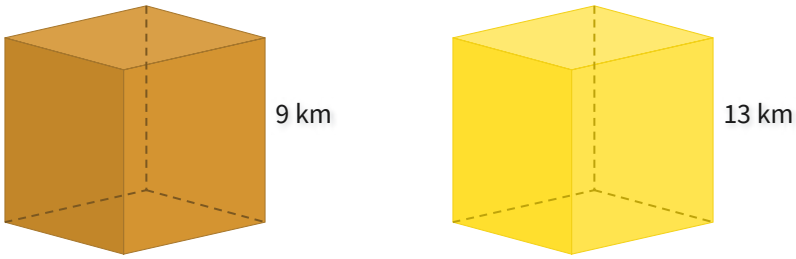

The figures below are similar. What is a?

a 13 km

☐ kilometers

Show your work

#11

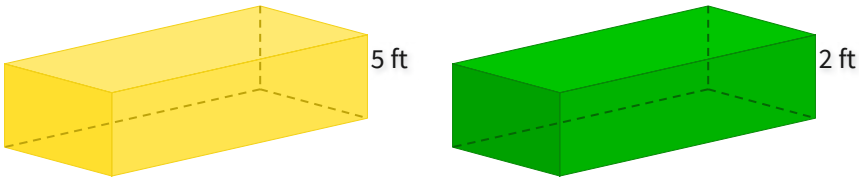

The figures below are similar. What is e?

e 4 ft

☐ feet

Show your work

#12

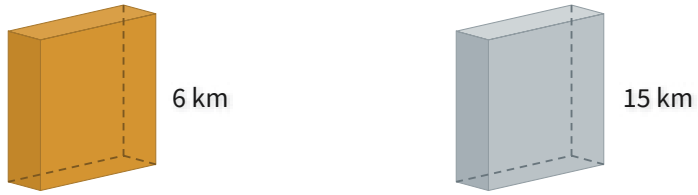

The figures below are similar. What is h?

2 km h

- 3 kilometers
- 6 kilometers
- 5 kilometers
- 4 kilometers

Show your work

TeachMe, Inc. ©2024 All rights reserved.

Question	Answer
#1	choice 3
#2	choice 3
#3	choice 4
#4	choice 2
#5	5
#6	3
#7	3
#8	4
#9	8
#10	9
#11	10
#12	choice 3

TeachMe, Inc. ©2024 All rights reserved.