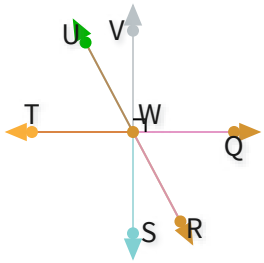

#1

Select all angles that are supplementary to ∠RWT.

- ∠SWT
- ∠QWR
- ∠TWV
- ∠VWQ

Show your work

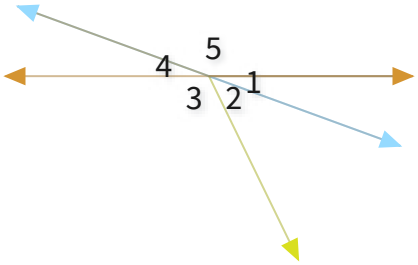

#2

Select all angles that are supplementary to ∠1.

- ∠4
- ∠5
- ∠2
- ∠3

Show your work

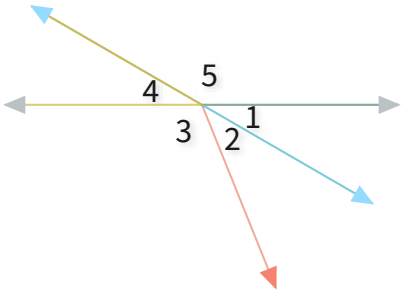

#3

Which angle is supplementary to ∠5?

∠ _____

Show your work

TeachMe, Inc. ©2024 All rights reserved.

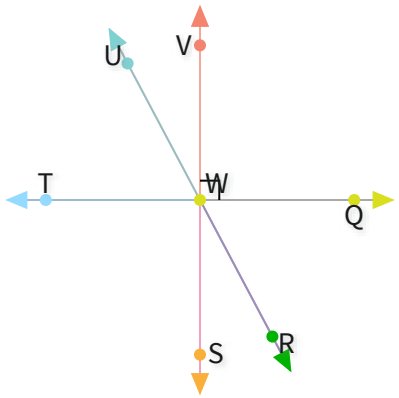

#4

Which angle is complementary to ∠RWS?

∠

Show your work

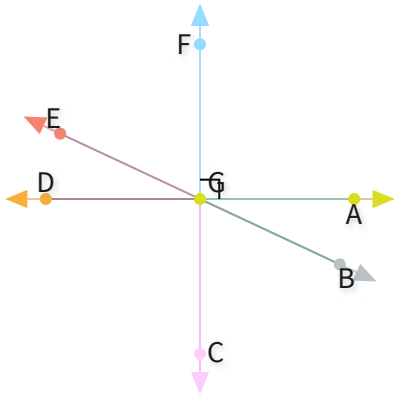

#5

Which angle is supplementary to ∠BGD?

∠

Show your work

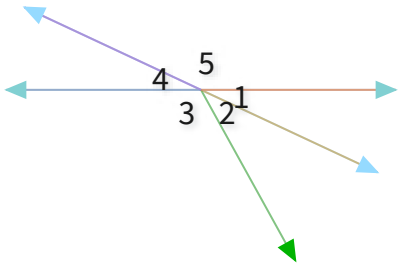

#6

Select all angles that are supplementary to ∠5

- ∠1
- ∠4
- ∠3
- ∠2

Show your work

TeachMe, Inc. ©2024 All rights reserved.

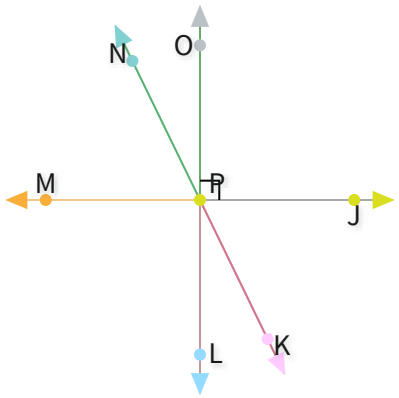

#7

Which angle is complementary to ∠JPK?

∠

Show your work

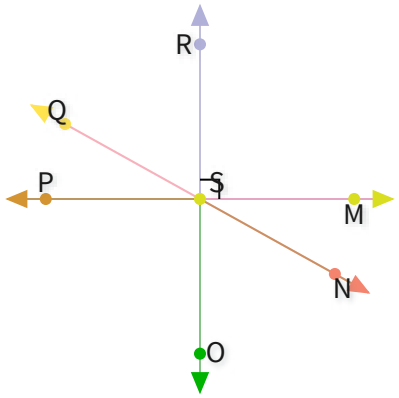

#8

Which angle is vertical to ∠NSP?

∠

Show your work

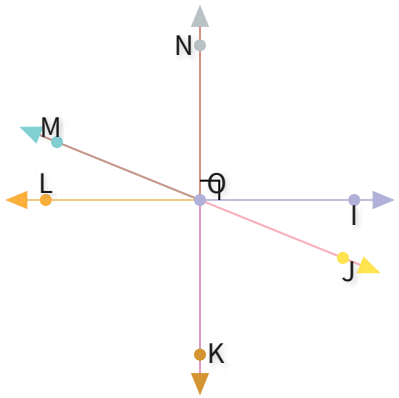

#9

Which angle is vertical to ∠JOK?

∠

Show your work

TeachMe, Inc. ©2024 All rights reserved.

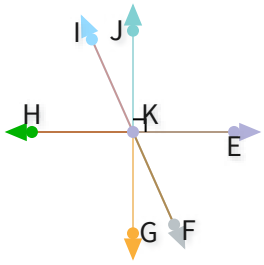

#10

Select all angles that are supplementary to ∠FKH.

- ∠HKI
- ∠FKH
- ∠EKF
- ∠IKJ

Show your work

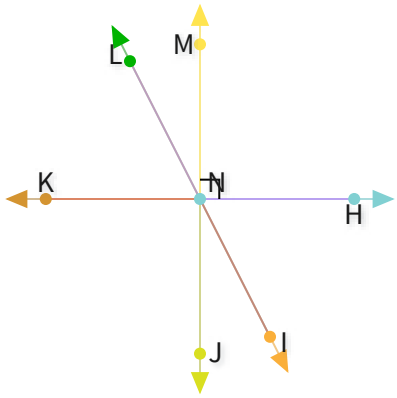

#11

Which angle is supplementary to ∠HNI?

∠ _____

Show your work

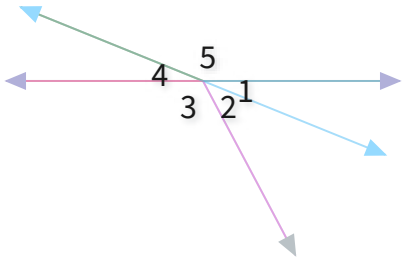

#12

Select all angles that are adjacent to ∠4.

- ∠1
- ∠5
- ∠3
- ∠2

Show your work

TeachMe, Inc. ©2024 All rights reserved.

Question	Answer
#1	choice 2
#2	choice 2
#3	4 or 1
#4	QWR or TWU
#5	AGB or DGE
#6	choice 1, choice 2
#7	KPL or NPO
#8	QSM
#9	MON
#10	choice 3, choice 1
#11	INK or LNH
#12	choice 3, choice 2

TeachMe, Inc. ©2024 All rights reserved.