Name:

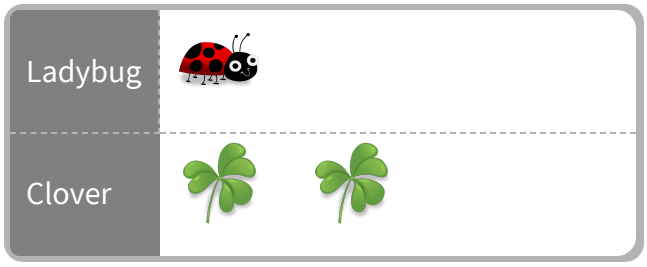

#1

At the store, Jacob bought some ladybugs and clovers. He made a picture graph of the supplies he bought. Did Jacob buy more ladybugs or clovers?

○ clovers ○ ladybugs

Show your work

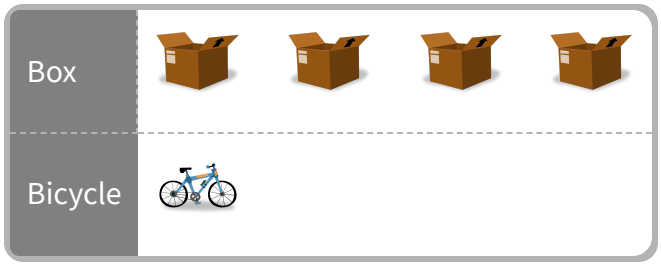

#2

At the store, Sarah bought some boxes and bicycles. She made a picture graph of the supplies she bought. How many bicycles did she buy?

☐ bicycles

Show your work

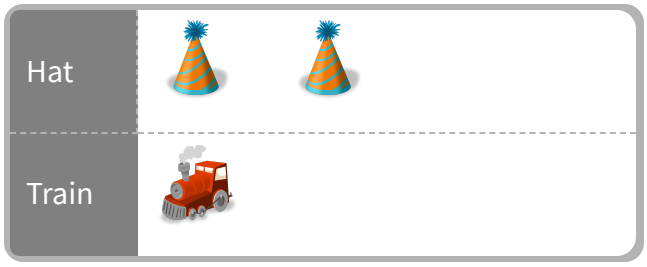

#3

At the store, Zachary bought some hats and trains. He made a picture graph of the supplies he bought. Did Zachary buy more hats or trains?

○ trains ○ hats

Show your work

TeachMe, Inc. ©2025 All rights reserved.

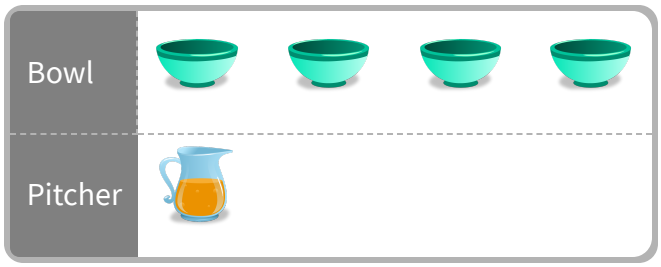

#4

At the store, Mason bought some bowls and pitchers. He made a picture graph of the supplies he bought. How many bowls did he buy?

☐ bowls

Show your work

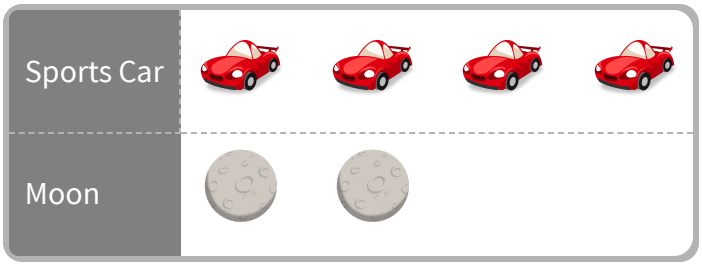

#5

At the store, Anthony bought some sports cars and moons. He made a picture graph of the supplies he bought. How many moons did he buy?

☐ moons

Show your work

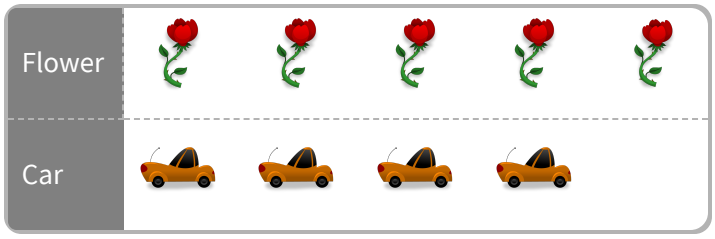

#6

At the store, Avery bought some flowers and cars. She made a picture graph of the supplies she bought. How many cars did she buy?

☐ cars

Show your work

TeachMe, Inc. ©2025 All rights reserved.

#7

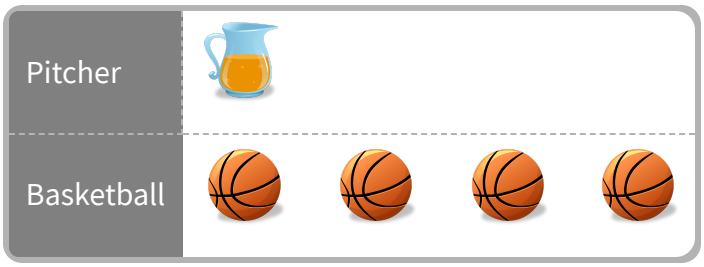

At the store, Gabriel bought some pitchers and basketballs. He made a picture graph of the supplies he bought. How many pitchers did he buy?

_____ pitchers

Show your work

#8

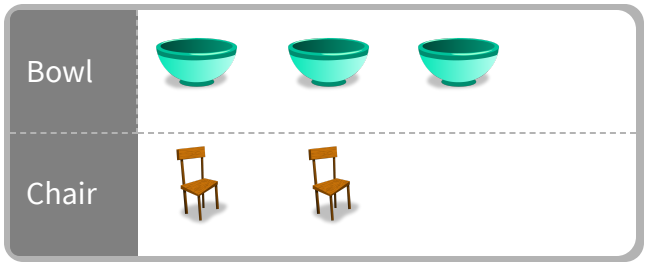

At the store, Diana bought some bowls and chairs. She made a picture graph of the supplies she bought. How many chairs did she buy?

_____ chairs

Show your work

#9

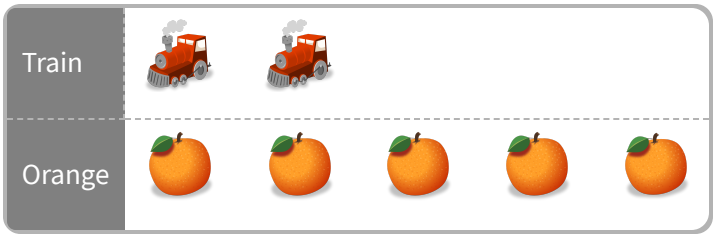

At the store, Olivia bought some trains and oranges. She made a picture graph of the supplies she bought. How many oranges did she buy?

_____ oranges

Show your work

TeachMe, Inc. ©2025 All rights reserved.

#10

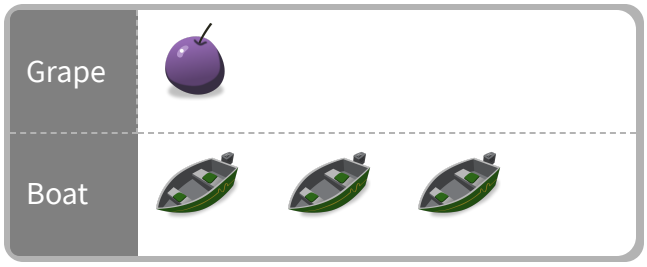

At the store, Maya bought some grapes and boats. She made a picture graph of the supplies she bought. Did Maya buy more grapes or boats?

○ grapes ○ boats

Show your work

#11

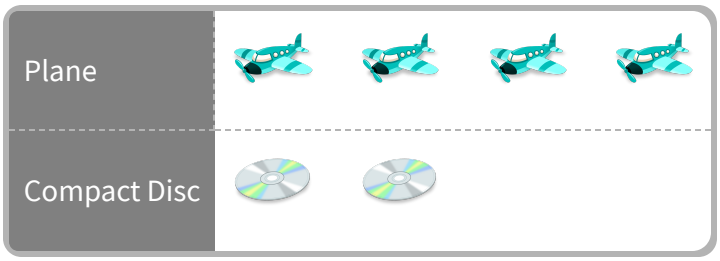

At the store, Brayden bought some planes and compact discs. He made a picture graph of the supplies he bought. Did Brayden buy less planes or compact discs?

○ compact discs ○ planes

Show your work

#12

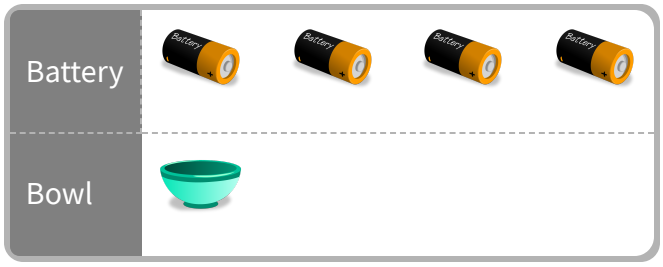

At the store, Makayla bought some batteries and bowls. She made a picture graph of the supplies she bought. Did Makayla buy more batteries or bowls?

○ batteries ○ bowls

Show your work

TeachMe, Inc. ©2025 All rights reserved.

Question	Answer
#1	choice 1
#2	1
#3	choice 2
#4	4
#5	2
#6	4
#7	1
#8	2
#9	5
#10	choice 2
#11	choice 1
#12	choice 1

Math Games
TeachMe, Inc. ©2025 All rights reserved.