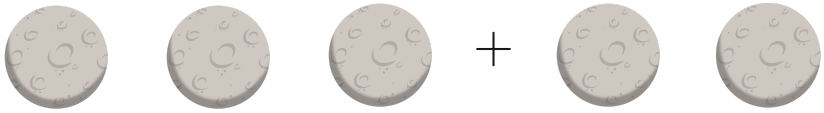

#1

Add

= ?

- 2
- 4
- 8
- 5

Show your work

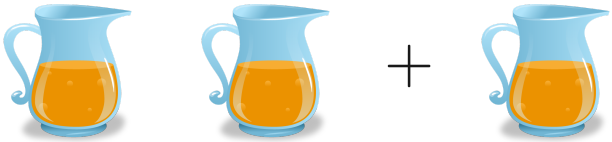

#2

Add

= ☐

Show your work

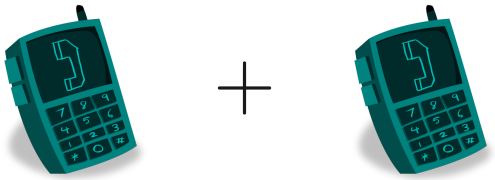

#3

Add

= ☐

Show your work

TeachMe, Inc. ©2025 All rights reserved.

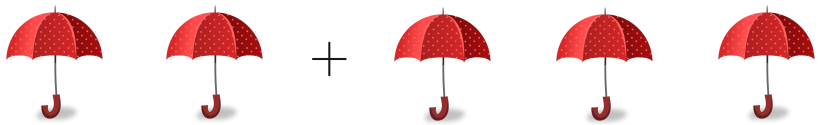

#4

Add

= ☐

Show your work

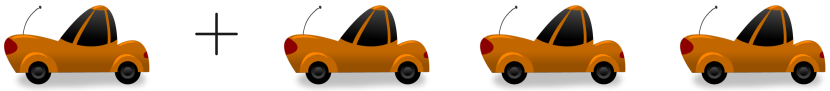

#5

Add

= ☐

Show your work

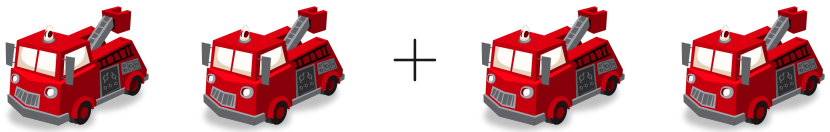

#6

Add

= ?

- ○ 7
- ○ 4
- ○ 1
- ○ 3

Show your work

TeachMe, Inc. ©2025 All rights reserved.

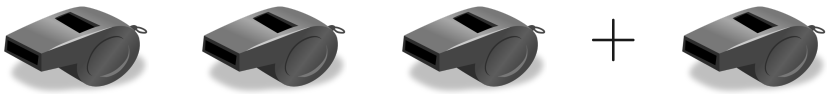

#7

Add

= ☐

Show your work

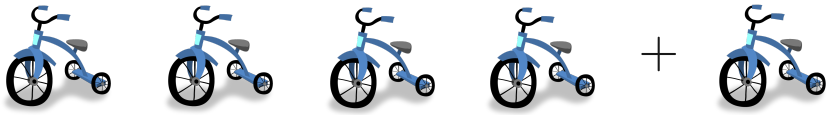

#8

Add

= ☐

Show your work

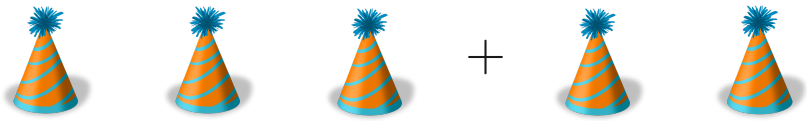

#9

Add

= ☐

Show your work

TeachMe, Inc. ©2025 All rights reserved.

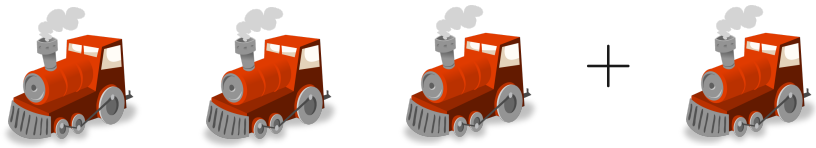

#10

Add

= ?

- 4
- 2
- 5
- 3

Show your work

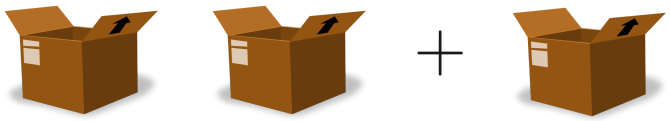

#11

Add

= ?

- 0
- 2
- 4
- 3

Show your work

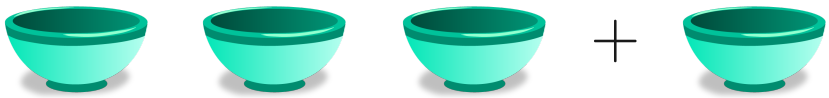

#12

Add

= ?

- 4
- 5
- 2
- 6

Show your work

TeachMe, Inc. ©2025 All rights reserved.

Question	Answer
#1	5
#2	3
#3	2
#4	5
#5	4
#6	4
#7	4
#8	5
#9	5
#10	4
#11	3
#12	4

TeachMe, Inc. ©2025 All rights reserved.