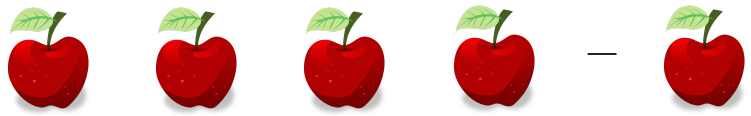

#1

Subtract

= ?

- 6
- 4
- 2
- 3

Show your work

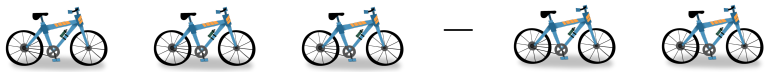

#2

Subtract

= ☐

Show your work

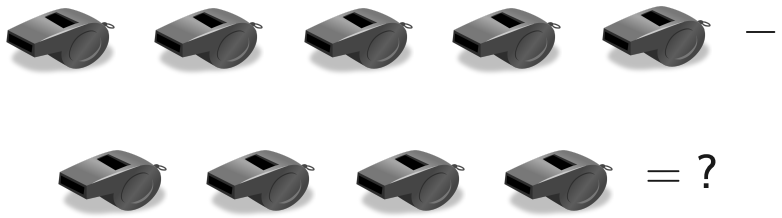

#3

Subtract

= ?

- 0
- 3
- 1
- 4

Show your work

TeachMe, Inc. ©2025 All rights reserved.

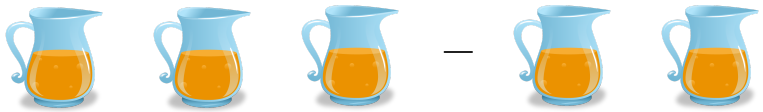

#4

Subtract

= ?

- 3
- 0
- 1
- 4

Show your work

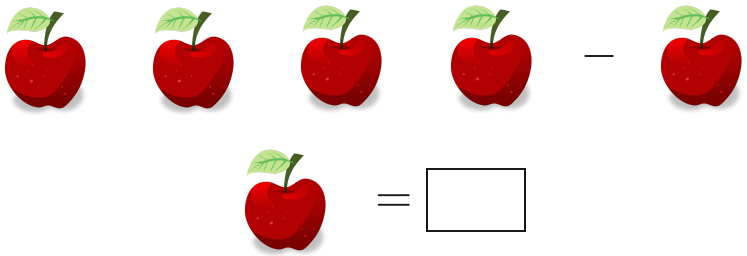

#5

Subtract

= ☐

Show your work

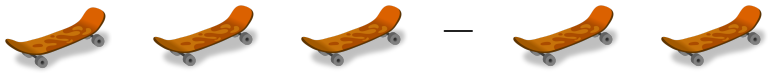

#6

Subtract

= ?

- 1
- 4
- 3
- 2

Show your work

TeachMe, Inc. ©2025 All rights reserved.

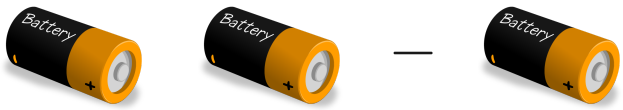

#7

Subtract

= ☐

Show your work

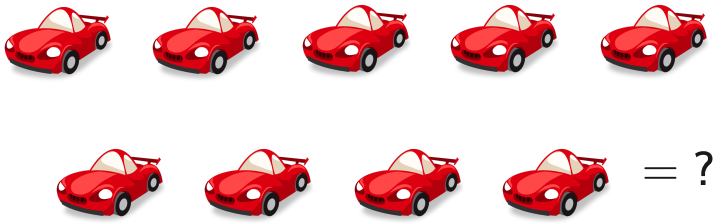

#8

Subtract

= ?

- 0
- 3
- 1
- 2

Show your work

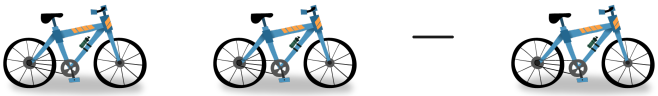

#9

Subtract

= ?

- 1
- 4
- 2
- 0

Show your work

TeachMe, Inc. ©2025 All rights reserved.

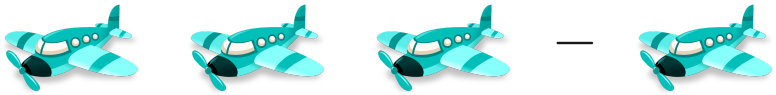

#10

Subtract

= ☐

Show your work

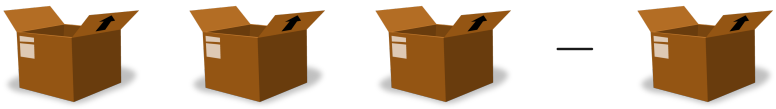

#11

Subtract

= ?

- 2
- 3
- 5
- 0

Show your work

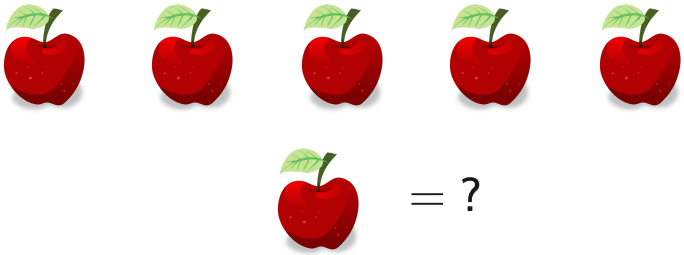

#12

Subtract

= ?

- 1
- 5
- 2
- 4

Show your work

TeachMe, Inc. ©2025 All rights reserved.

Question	Answer
#1	3
#2	1
#3	1
#4	1
#5	2
#6	1
#7	1
#8	1
#9	1
#10	2
#11	2
#12	4

Math Games
TeachMe, Inc. ©2025 All rights reserved.