Name:

#1

How do you make 3?

3 – 0 | 3 – 2 | 3 – 1 | 2 – 1

Show your work

#2

How do you make 4?

5 – 1 | 5 – 4 | 4 – 3 | 5 – 3

Show your work

#3

How do you make 3?

3 – 2 | 4 – 2 | 4 – 1 | 4 – 3

Show your work


TeachMe, Inc. ©2024 All rights reserved.

#4

How do you make 4?

2 – 1 4 – 2 4 – 0 4 – 1

Show your work

#5

How do you make 4?

5 – 2 5 – 0 5 – 1 2 – 0

Show your work

#6

How do you make 3?

3 – 0 3 – 2 3 – 1 2 – 1

Show your work


TeachMe, Inc. ©2024 All rights reserved.

#7

How do you make 1?

5 – 4 5 – 2 5 – 0 2 – 0

Show your work

#8

How do you make 1?

5 – 4 5 – 2 5 – 0 2 – 0

Show your work

#9

How do you make 3?

5 – 3 5 – 2 3 – 1 5 – 1

Show your work


TeachMe, Inc. ©2024 All rights reserved.

#10

How do you make 3?

4 – 3 3 – 2 4 – 2 4 – 1

Show your work

#11

How do you make 4?

4 – 1 2 – 1 4 – 2 4 – 0

Show your work

#12

How do you make 2?

5 – 1 5 – 0 5 – 3 1 – 0

Show your work


TeachMe, Inc. ©2024 All rights reserved.

| Question | Answer |
|---|---|
| #1 | choice 1 |
| #2 | choice 1 |
| #3 | choice 3 |
| #4 | choice 3 |
| #5 | choice 3 |
| #6 | choice 1 |
| #7 | choice 1 |
| #8 | choice 1 |
| #9 | choice 2 |
| #10 | choice 4 |
| #11 | choice 4 |
| #12 | choice 3 |

Math Games
TeachMe, Inc. ©2024 All rights reserved.